Worksheets for 2nd Term

Ministry of Education

Fun with Numbers

Interactive Radio Instruction (IRI) for Mathematics

REVISED 2008

Grade 1

A GOG/IDB Project - BEAMS

MINISTRY OF EDUCATION

FUN WITH NUMBERS - GRADE 1

WORKSHEETS FOR 2nd TERM

Writing Team: Samatha Joseph (Team Leader)
Namela Baynes-Henry
Norma Stephney
Rachael Tyrell
Louise Perera

Illustrators: Sean Thomas
Osbert Arthur
Timothy Whyte

Cover designed by: Alvaro Cisneros (IRI Consultant)

Formative Evaluation: Joseph Mc Kenzie
Claudette Fredericks
Nizam Bacchus
Waleema Abrahime

Transcription: Carol Bess

Designed and Reviewed by: Noemi de Carter, IRI Mathematics Specialist
Education Development Center, Inc. (EDC)

Ministry of Education, Georgetown, Guyana - Year 2008
Basic Education Access and Management Support – BEAMS

©This is the property of the Ministry of Education of Guyana, sale is prohibited.

Fun with Numbers - Grade 1

WORKSHEETS FOR 2nd TERM

REVISED EDITION
GEORGETOWN - GUYANA
2008

NAME _____ **LESSON** **53**

21 24 23 22	_____	_____	$ _____
21 24 23 22	_____	_____	$ _____
21 24 23 22	_____	_____	$ _____

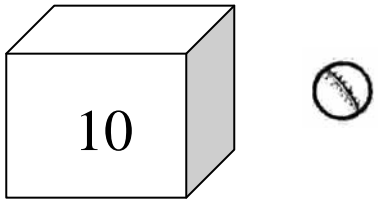
10

_____

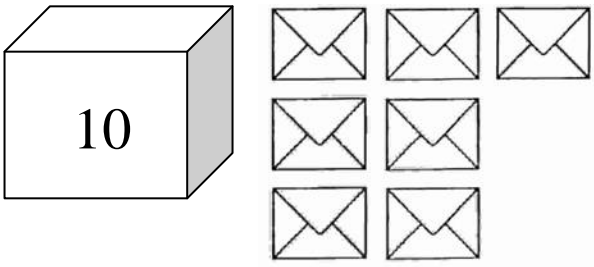
10

_____

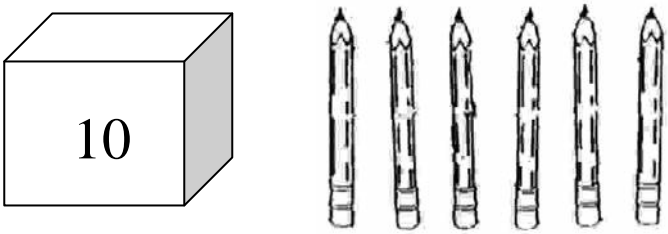
10

_____

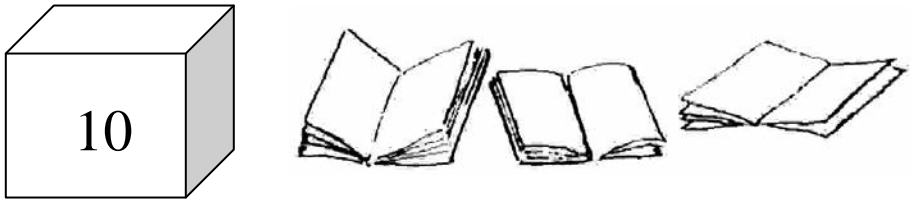
10

_____

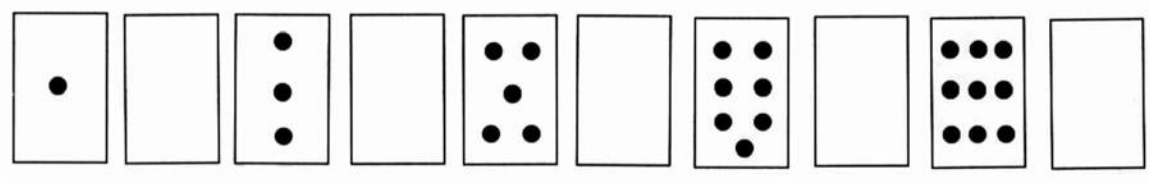

NAME _____ **LESSON** **54**

25 26 27 28 29	$ _____
25 26 27 28 29	$ _____
25 26 27 28 29	$ _____
25 26 27 28 29	_____
25 26 27 28 29	$ _____

1		3		5		7		9	

1			4			7			10

NAME _____ **LESSON** **55**

_____	_____	_____	6 7 9	$ _____
_____	_____	_____	9 8 6	$ _____
_____	_____	_____	3 7 5	$ _____

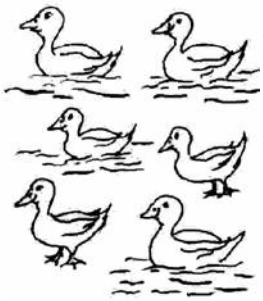 _____	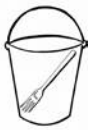 _____	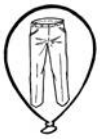 _____	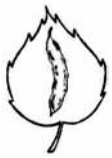 4 1 2	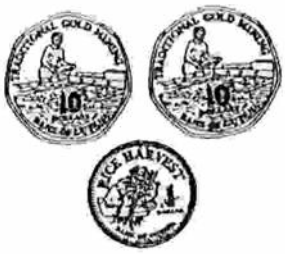 $ _____

20 _____

21 _____

22 _____

23 _____

24 _____

25 _____

26 _____

27 _____

28 _____

29 _____

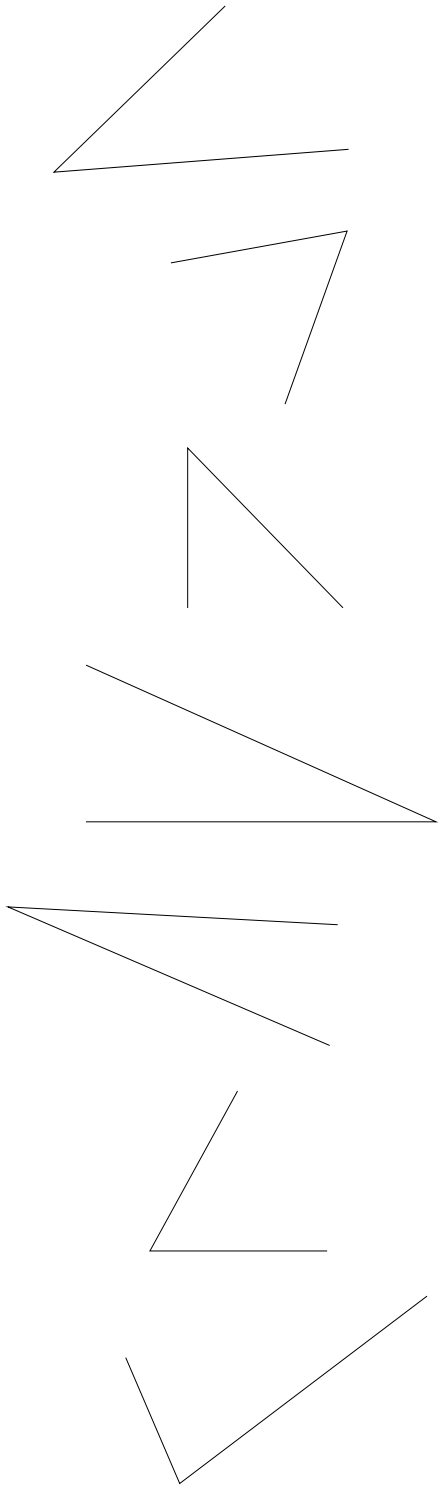

NAME _____ **LESSON** **56**

12 10 13	6 7 8 9 10	13 15 18
14 11 16	12 14	_____
19 17 13	_____	25 27 16
15 13 11	_____	_____

_____	10 12 13
_____	15 13 16
_____	22 25 28
_____	24 29 26
_____	25 29 5

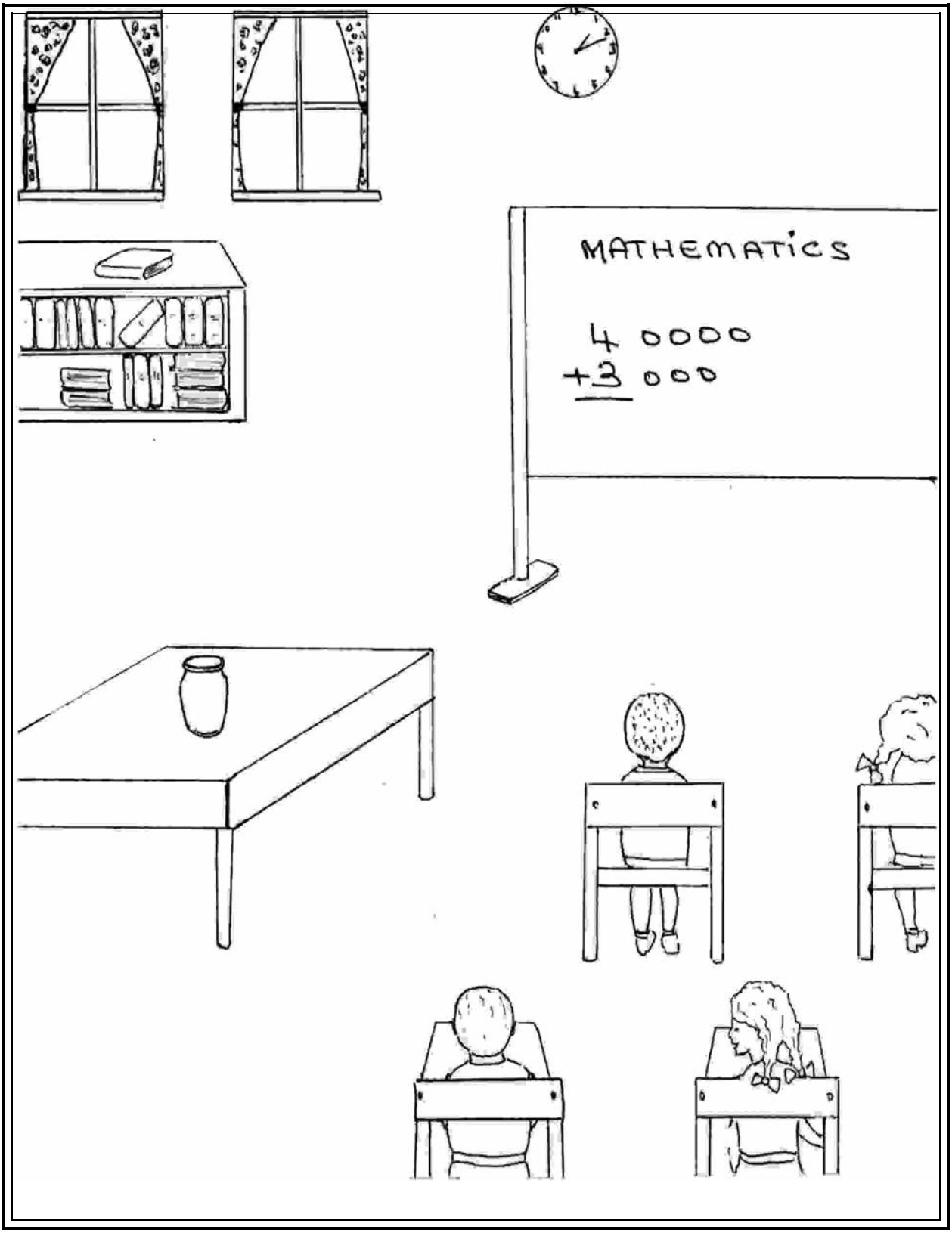

NAME _____ REVIEW – WEEK 14

SUNDAY			
MONDAY			
TUESDAY			
WEDNESDAY			
THURSDAY			
FRIDAY			
SATURDAY			

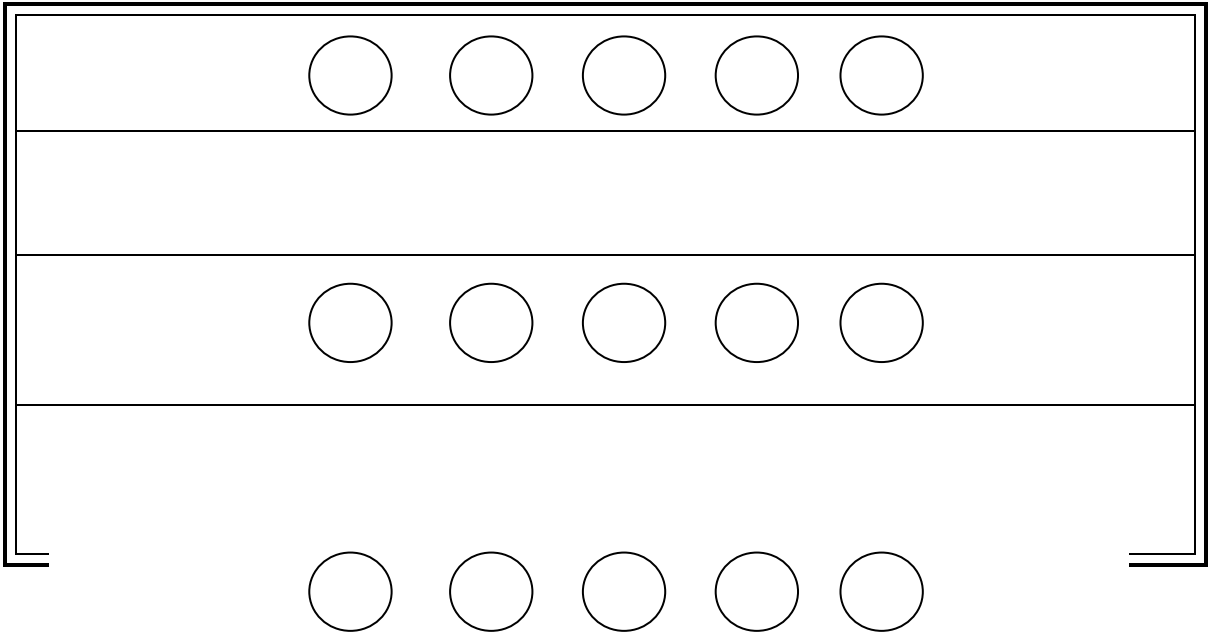

NAME _____ **LESSON** **57**

1 2 3 4 5	____	4 6 8
25 26 27 28 29	____	5 0 7
10 11 12 13 14	____	10 8 7
25 26 27 28 29	____	18 15 19
10 11 12 13 14	____	

1	2	3	4	5	6	7	8	9	10
11	12	13	14	15	16	17	18	19	20
21	22	23	24	25	26	27	28	29	30
31	32	33	34	35	36	37	38	39	40
41	42	43	44	45	46	47	48	49	50
51	52	53	54	55	56	57	58	59	60
61	62	63	64	65	66	67	68	69	70
71	72	73	74	75	76	77	78	79	80
81	82	83	84	85	86	87	88	89	90
91	92	93	94	95	96	97	98	99	100

NAME _____ **LESSON** **58**

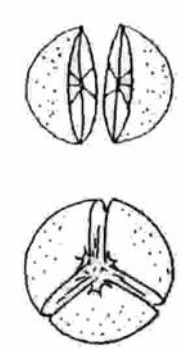	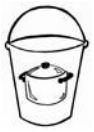 3 6 8	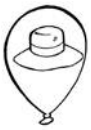 _____	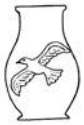 20 23 25
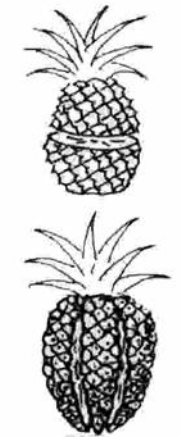	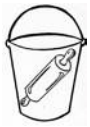 0 3 7	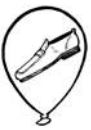 _____	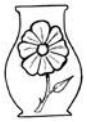 21 26 27
	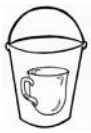 20 24 27	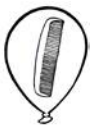 _____	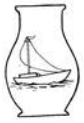 27 28 29
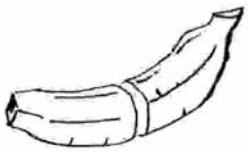 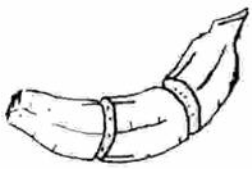	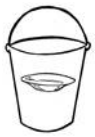 11 15 18	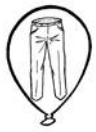 _____	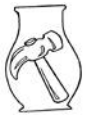 20 23 26
	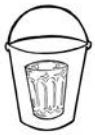 23 26 29	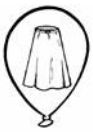 _____	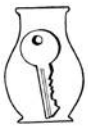 22 23 25

Drawings of Triangles:

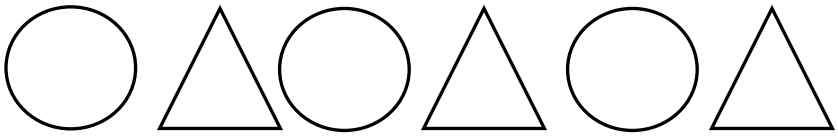

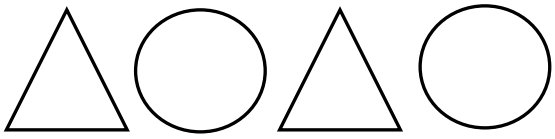

NAME _____ **LESSON** **60**

_____		_____	5 0 7
_____		_____	15 10 20
_____			13 11 15
_____		_____	28 23 27

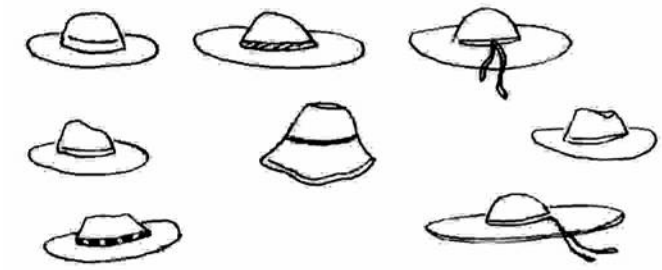 _____	Twelve _____
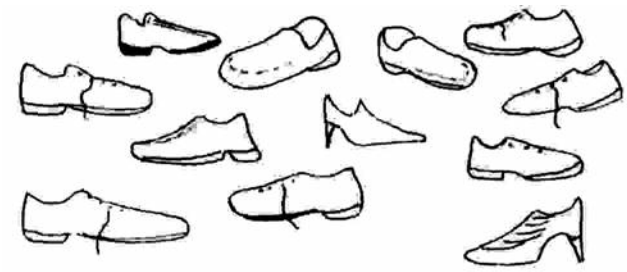 _____	Eleven _____
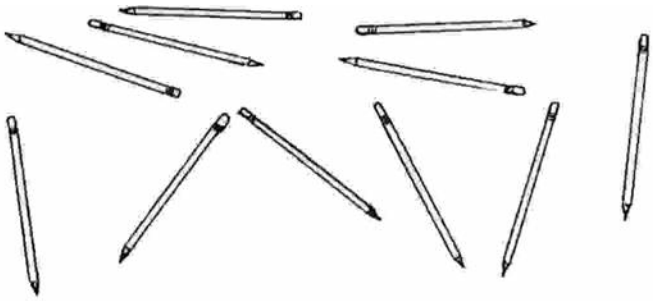 _____	Eight _____

NAME _____ **LESSON** **61**

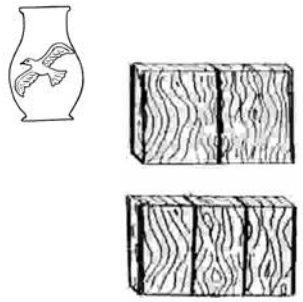	31 _____	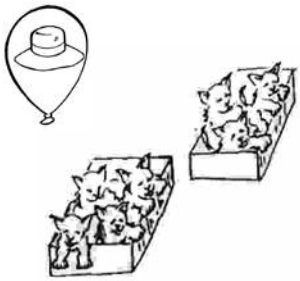	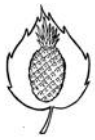 30 40 50
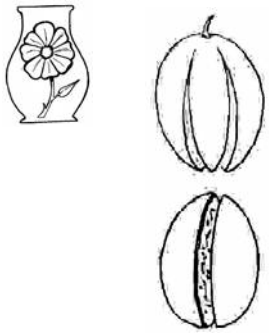	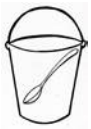 5 8	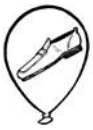 21 22 23	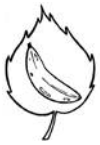 30 40 50
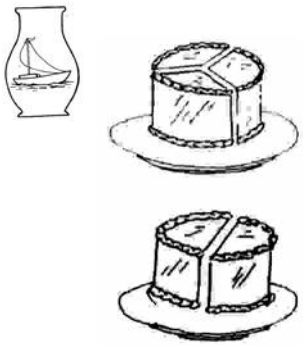	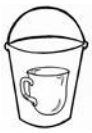 _____	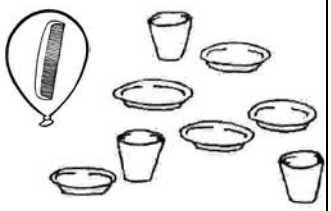 _____	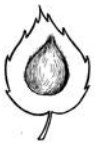 30 40 50
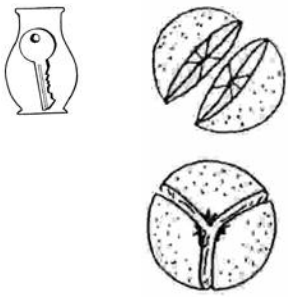	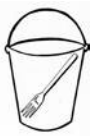 _____	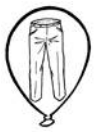 30 34 35	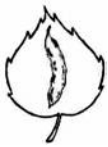 30 40 50
	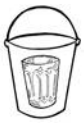 _____	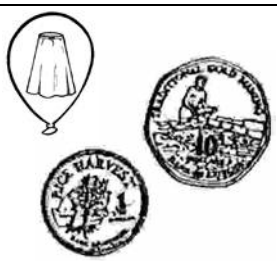 $_____	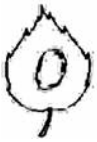 30 40 50

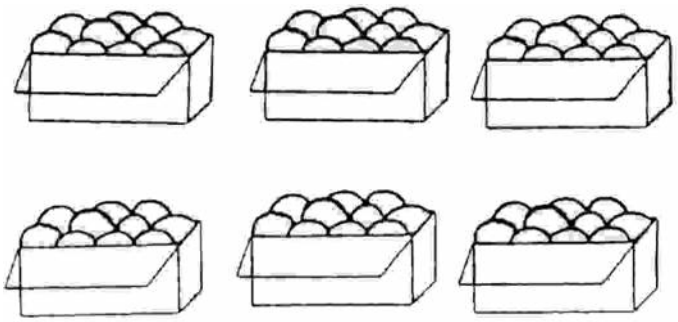

_____

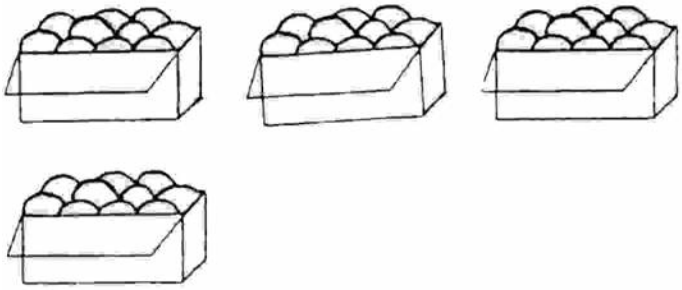

_____

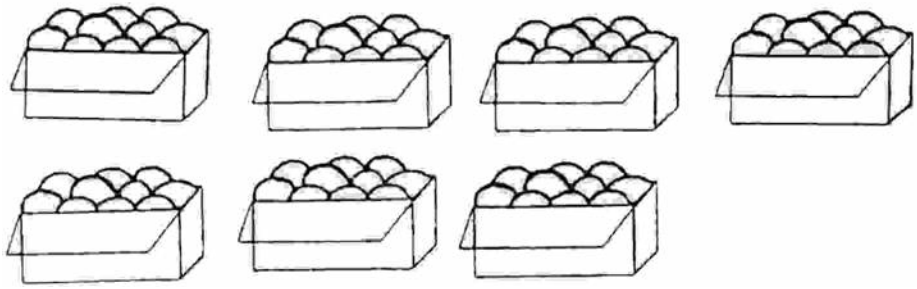

_____

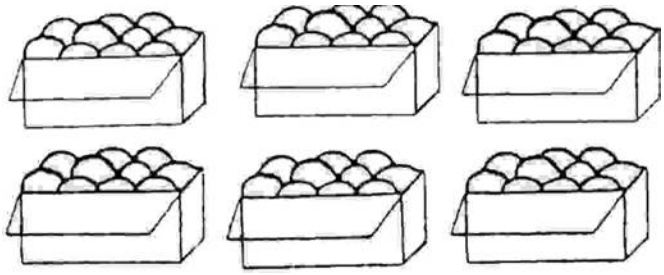

_____

NAME _____ **LESSON** **62**

30 40 50	_____	_____	60 70 80 90
30 40 50	_____	_____	60 70 80 90
30 40 50	_____	_____	60 70 80 90
30 40 50	_____	_____	60 70 80 90

3 + 2
0 + 4
2 + 7
0 + 0

NAME _____ **LESSON** **63**

_____	80 90 70 60	_____
_____	70 80 60 90	_____
_____	80 70 90 60	_____
_____	60 80 70 90	_____

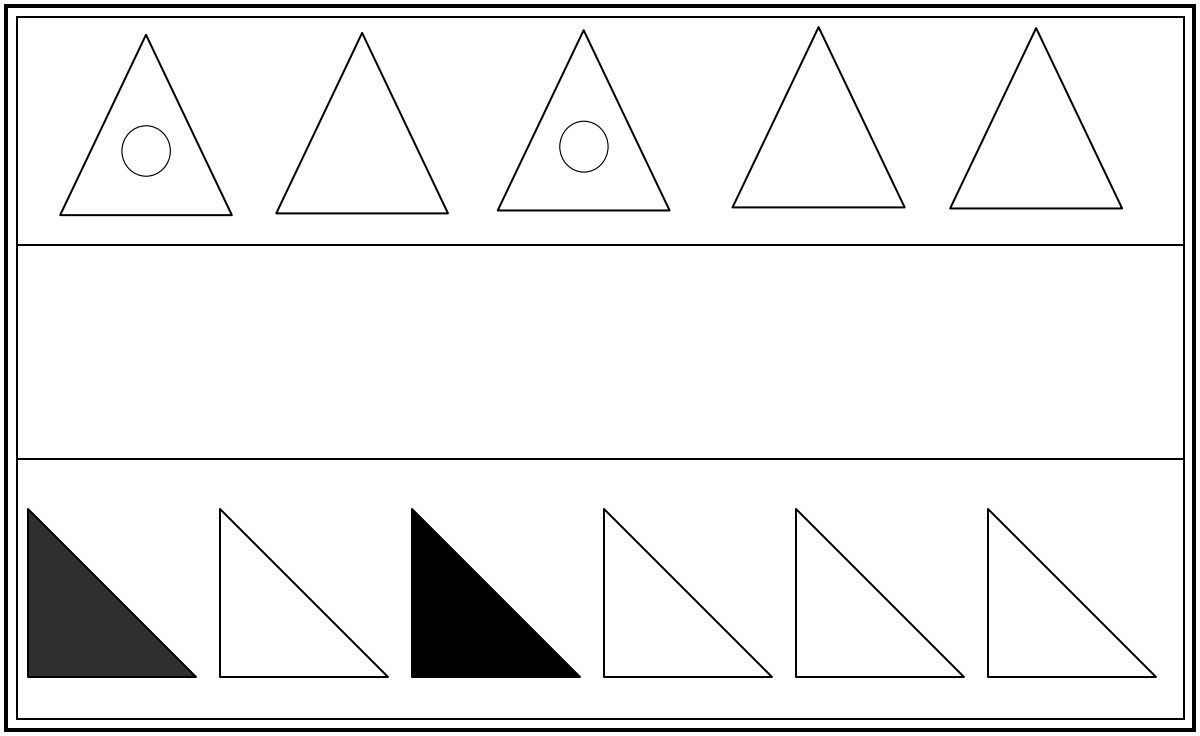

1	2	3	4	5	6	7	8	9	10
11	12	13	14	15	16	17	18	19	20
21	22	23	24	25	26	27	28	29	30
31	32	33	34	35	36	37	38	39	40
41	42	43	44	45	46	47	48	49	50
51	52	53	54	55	56	57	58	59	
61	62	63	64	65	66	67	68	69	
71	72	73	74	75	76	77	78	79	
81	82	83	84	85	86	87	88	89	
91	92	93	94	95	96	97	98	99	100

NAME _____ LESSON **64**

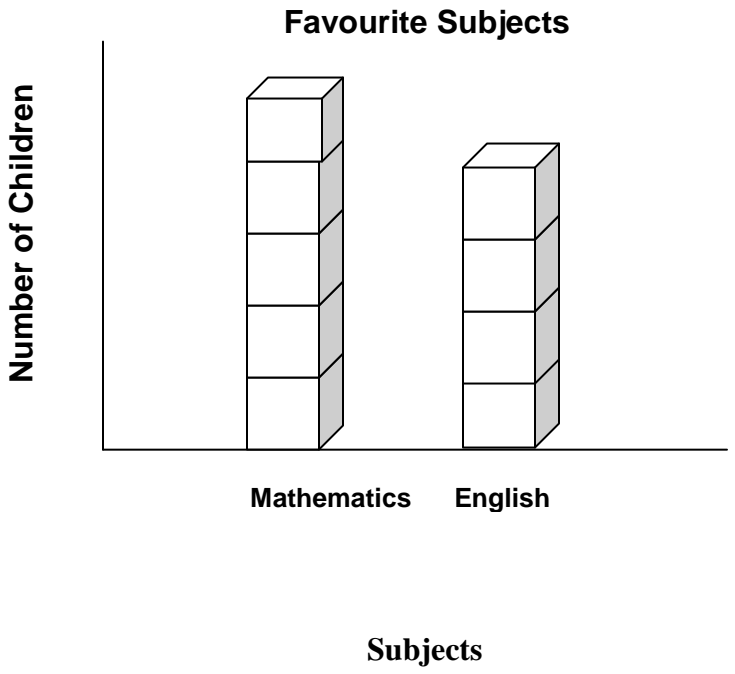

This graph shows the favourite subjects of a class of children

How many children like Mathematics? _____

How many children like English? _____

How many more children like Mathematics than English? _____

How many children are there altogether? _____

NAME _____ REVIEW – WEEK 16

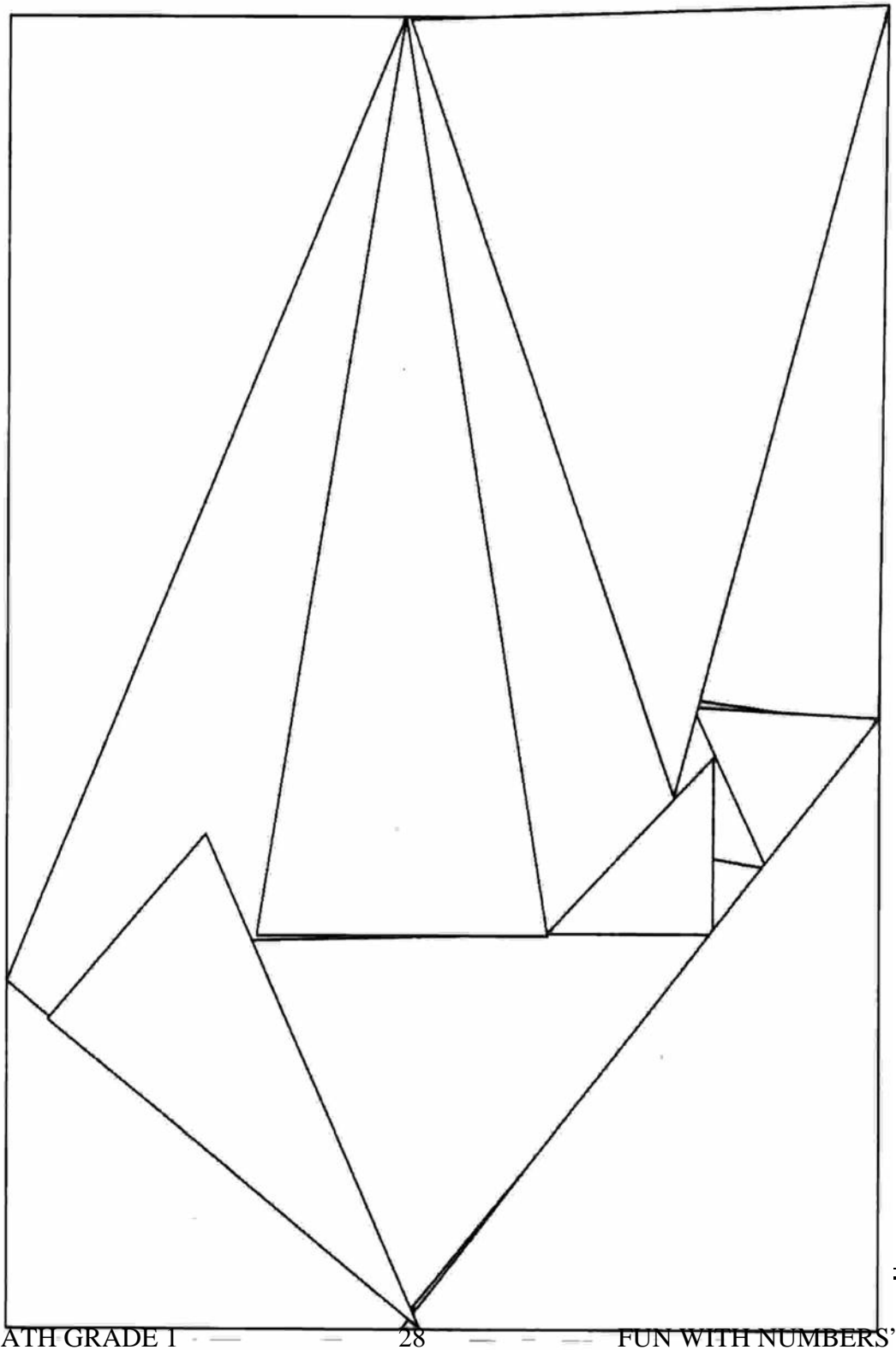

NAME _____ **LESSON 65**

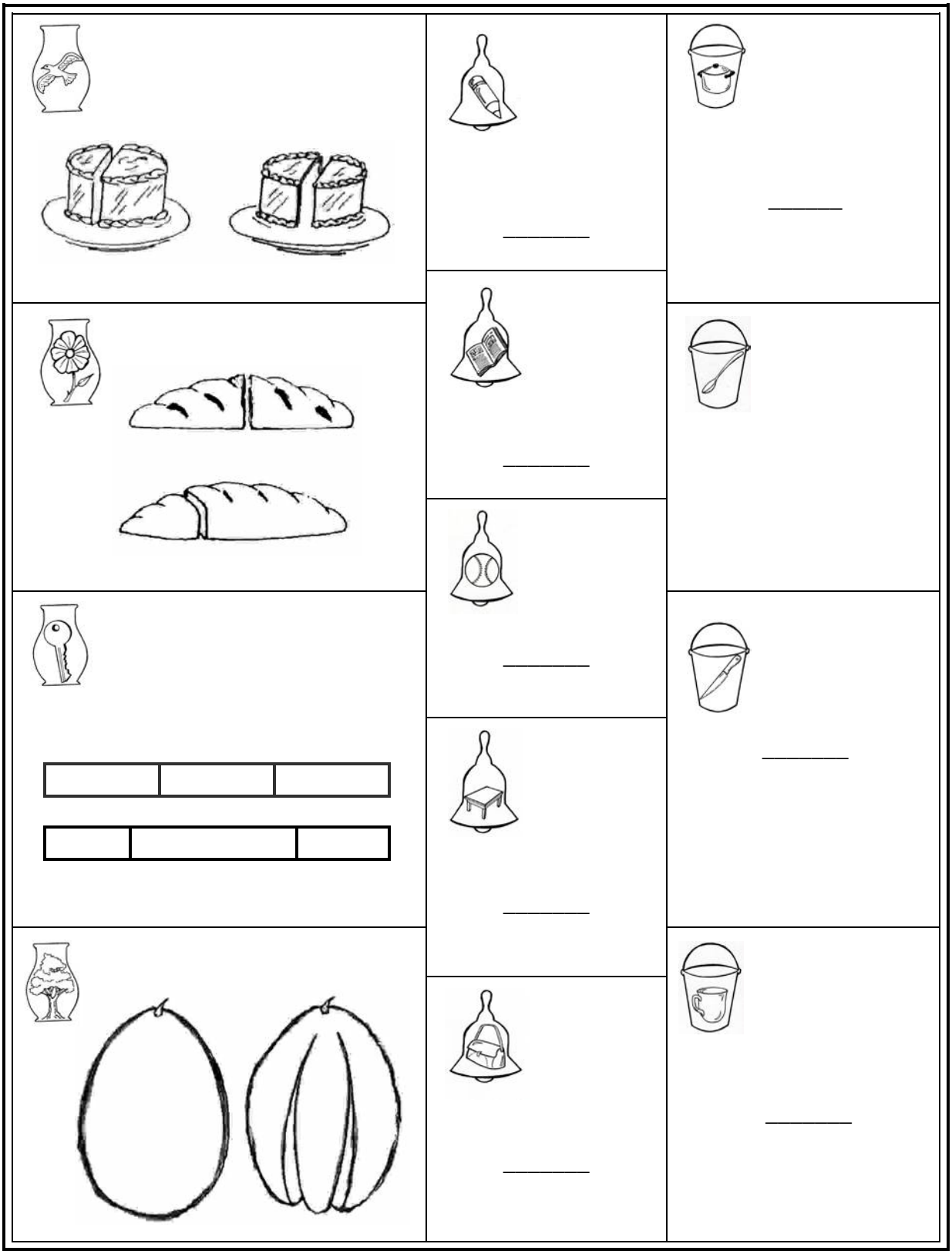

30 40 50	_____	13 ___
30 40 50	_____	27 ___
10 20 30	_____	25 ___
60 70 80	_____	24 ___
70 80 90	_____	15 ___

NAME _____ LESSON **65**

20	40	50	10	90	70	60	30	80
____	____	____	____	____	____	____	____	____

7 _____	9 _____
13 _____	8 _____
19 _____	16 _____

3 + 4	0 + 5
0 + 0	2 + 7

NAME _____ **LESSON** **66**

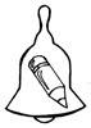

10 20 30 40

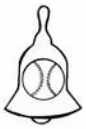

50 60 70 80

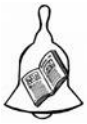

50 60 70 80

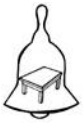

10 20 30 40

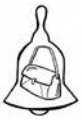

50 60 70 80

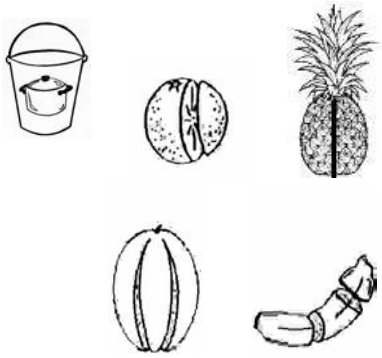

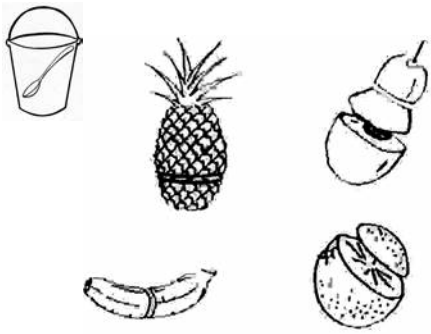

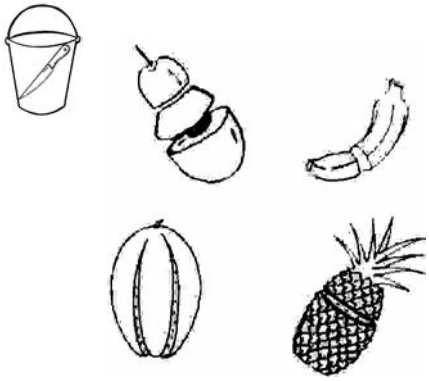

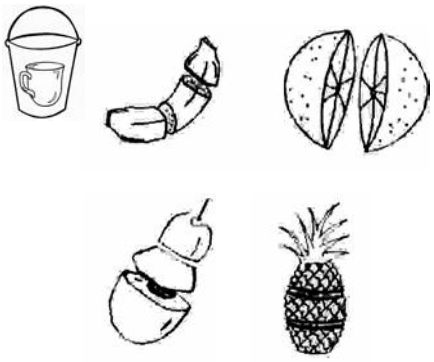

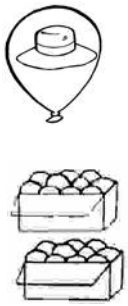

_____

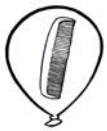

11 15

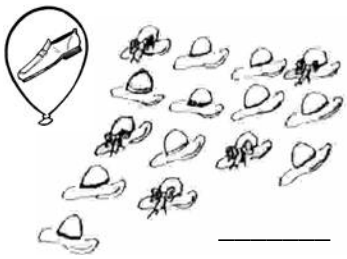

_____

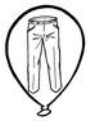

70

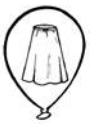

30 50

19 _____

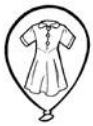

_____

NAME _____ **LESSON** **67**

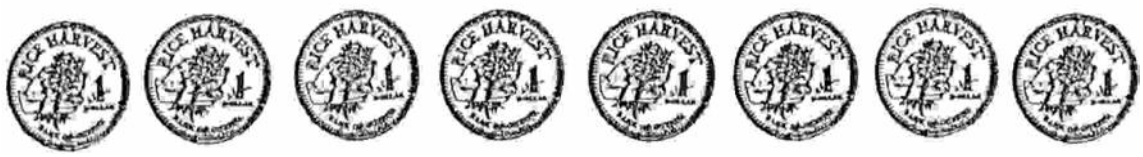

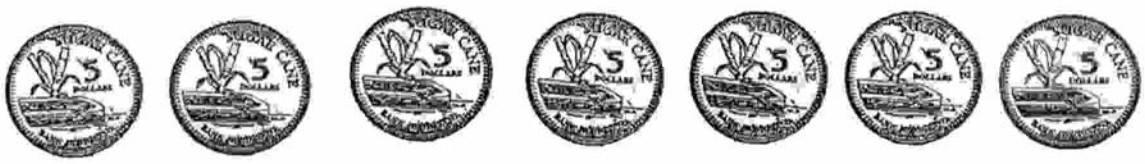

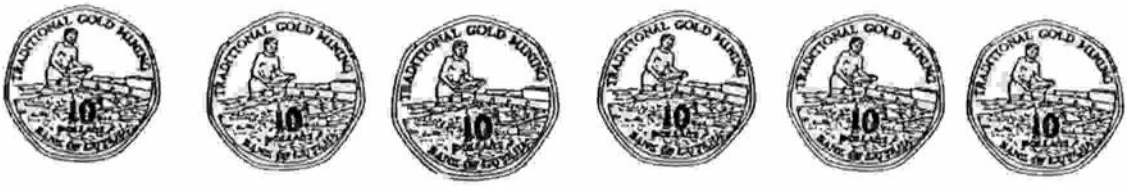

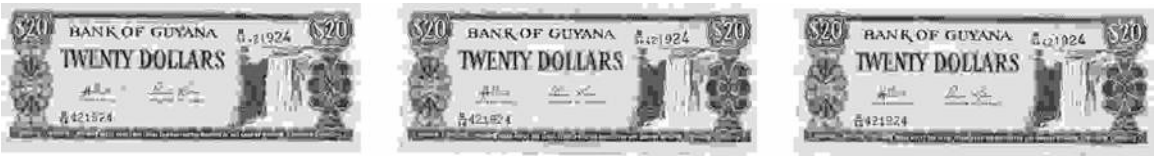

NAME _____ **LESSON** **68**

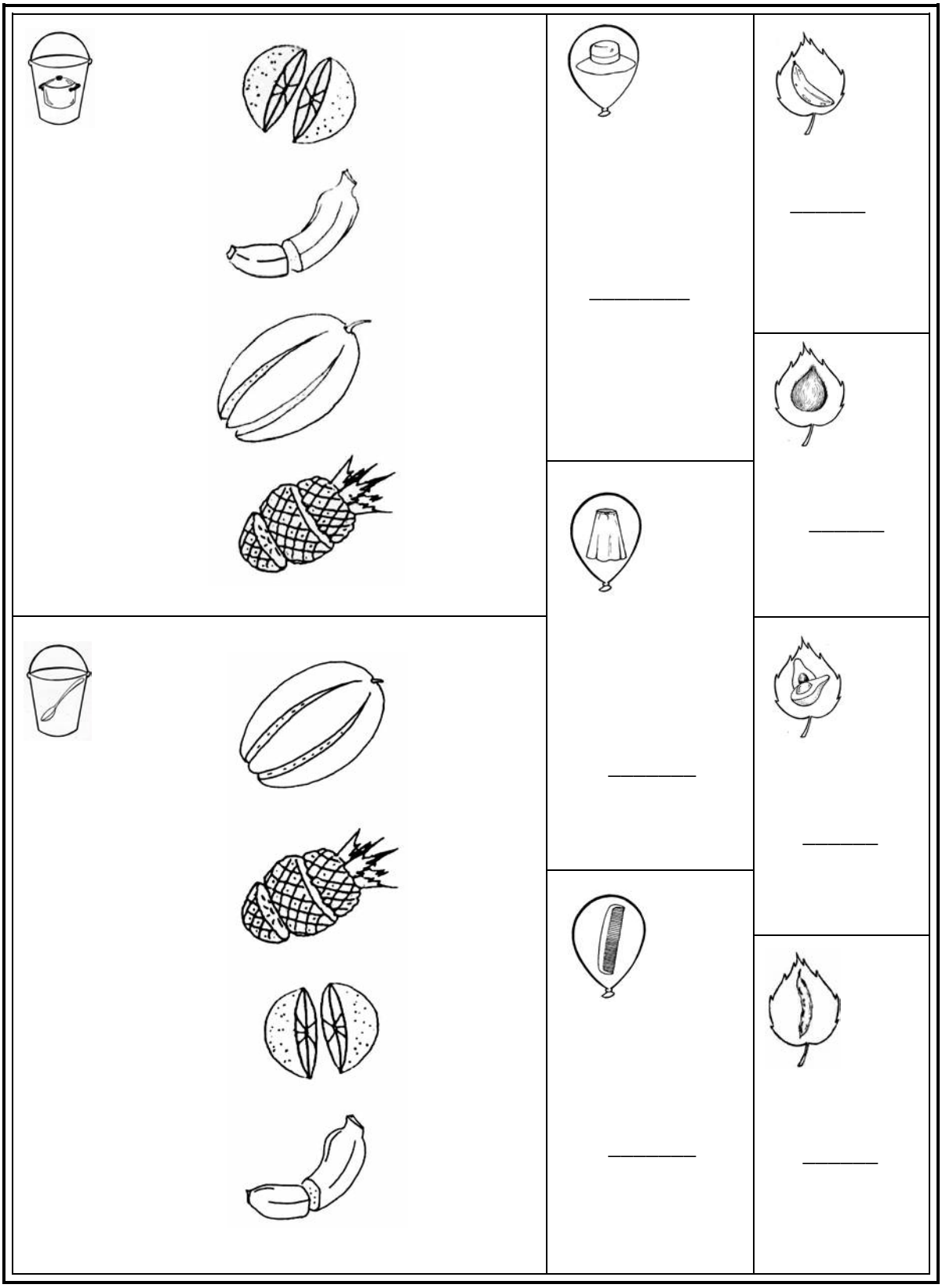

_____	$ _____
_____	$ _____
_____	$ _____
_____	$ _____

NAME_____ LESSON **69**

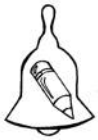

30 31 32 33 34 35 36 37 38 39

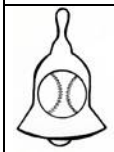

30 31 32 33 34 35 36 37 38 39

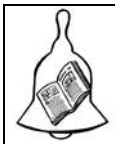

30 31 32 33 34 35 36 37 38 39

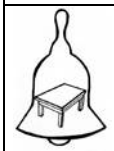

30 31 32 33 34 35 36 37 38 39

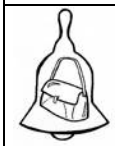

30 31 32 33 34 35 36 37 38 39

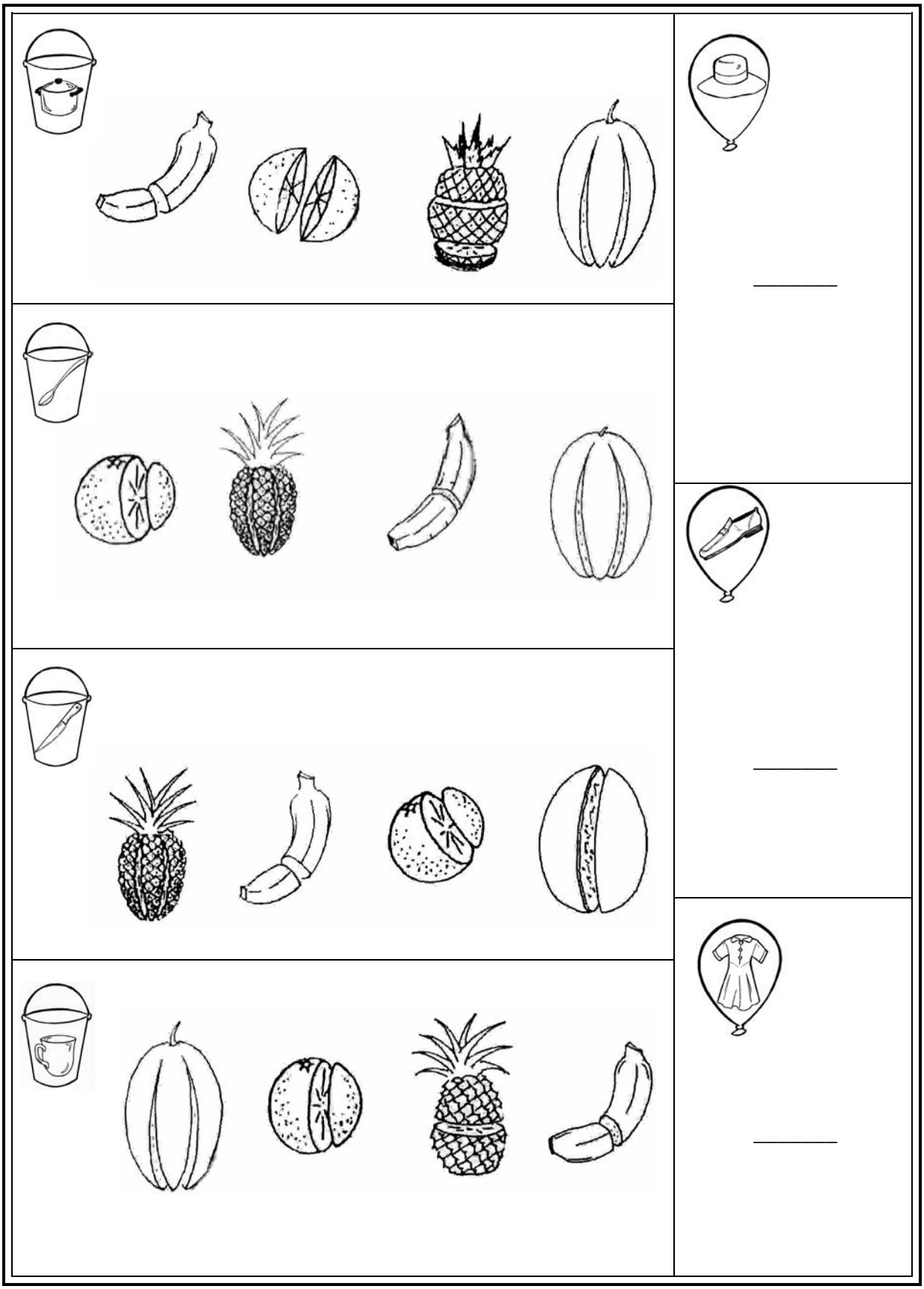

NAME_____ LESSON **69**

1 _ _ _	2 _ _ _
3 _ _ _ _ _	4 _ _ _ _
5 _ _ _ _	
6	eight
7	ten
8	six
9	seven
10	nine
6 _ _ _	
7 _ _ _ _ _	
8 _ _ _ _ _	
9 _ _ _ _	
10 _ _ _	

NAME_____ LESSON **70**

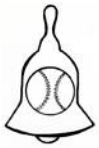

40 41 42 43 44 45

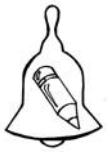

40 41 42 43 44 45

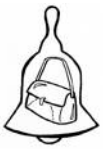

40 41 42 43 44 45

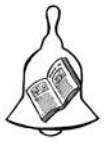

45 46 47 48 49 50

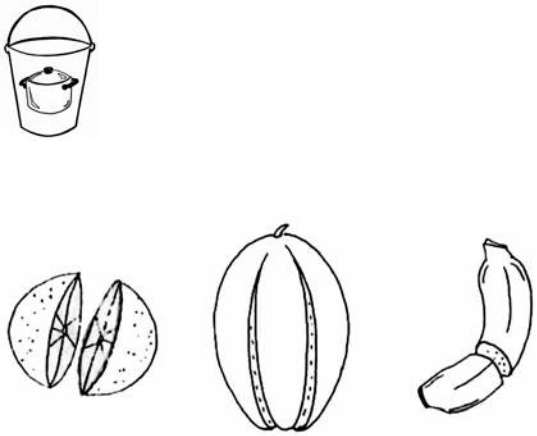

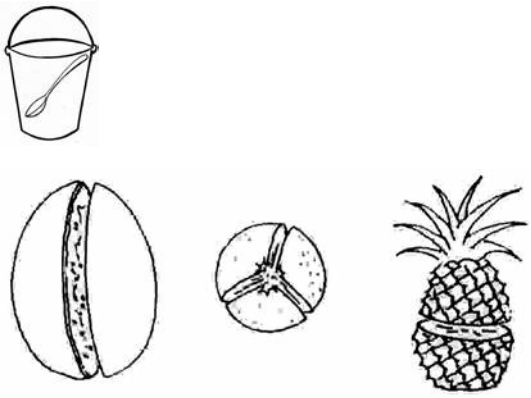

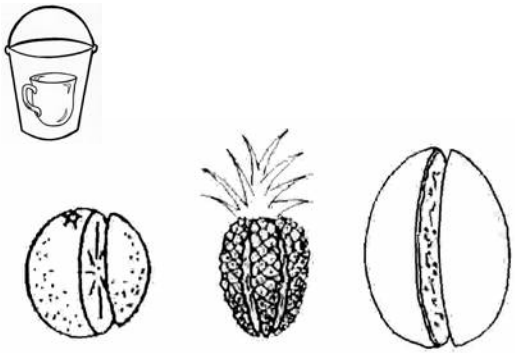

_____	46 47 48	_____	$ _____
_____	45 46 47	_____	$ _____
_____	41 42 43	_____	$ _____
_____	47 48 49	_____	$ _____
_____	40 41 42	_____	$ _____

NAME_____ LESSON **71**

55 56 57 58 59	20 22 26 29
55 56 57 58 59	20 12 25
55 56 57 58 59	50 60 70 80 90
55 56 57 58 59	
55 56 57 58 59	45 40 49

_____	_____	4 -1
_____	_____	5 -4
_____	_____	4 -3
_____	_____	5 -2
_____	_____	3 -1

NAME_____ LESSON **71**

52 45 3 24 6 29

13 10 8 47 1 36

22 30 2 30 5 41 18

21 4 7 14 19 23

50 27 44 59 12

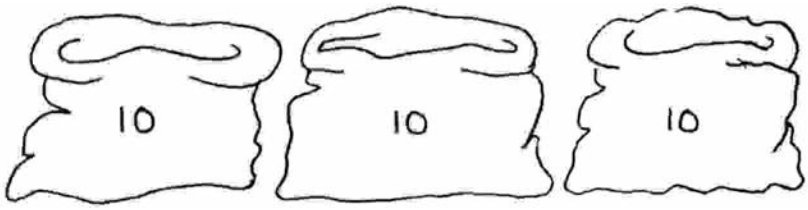

_____

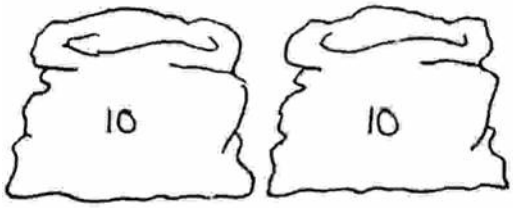

_____

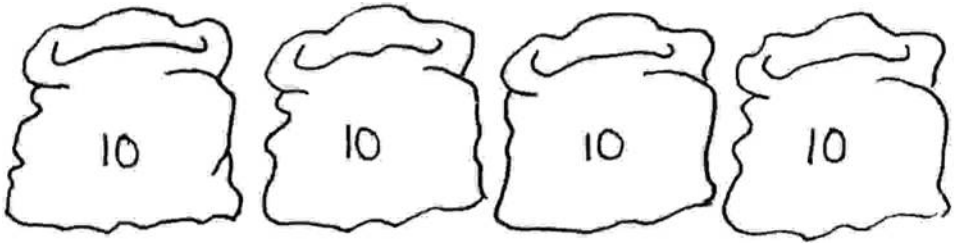

_____

NAME_____ **LESSON** **72**

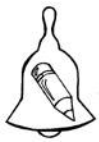

50 53 55

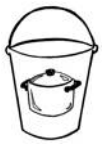

_____

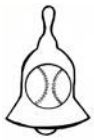

56 57 59

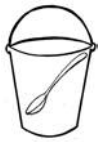

_____

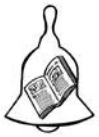

53 55 58

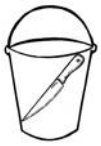

_____

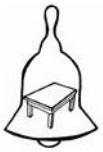

51 54 56

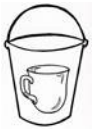

_____

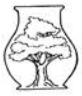

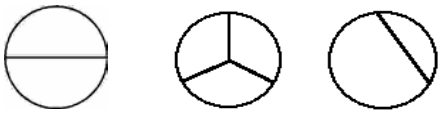

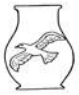

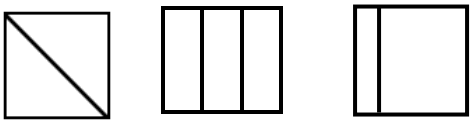

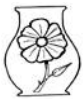

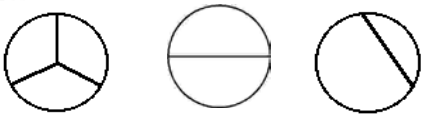

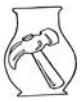

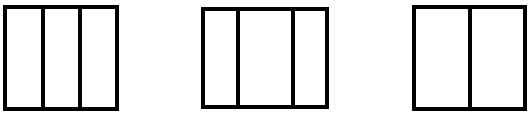

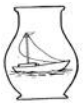

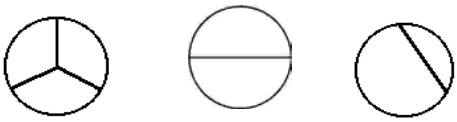

_____	30 10 70	$ _____
_____	60 50 30	$ _____
_____	90 20 40	$ _____
_____	70 50 80	$ _____

NAME_____ LESSON **72**

This graph shows the number of children that have cats or dogs at home.

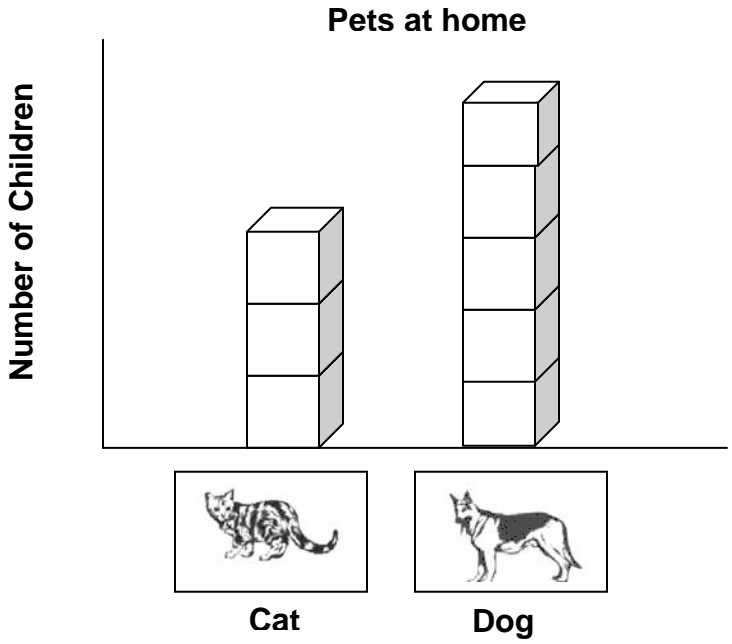

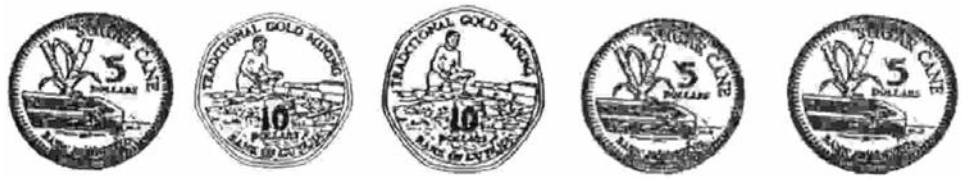

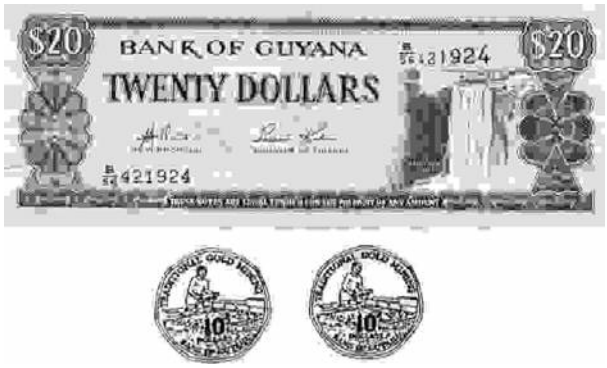

NAME_____ REVIEW - WEEK 18

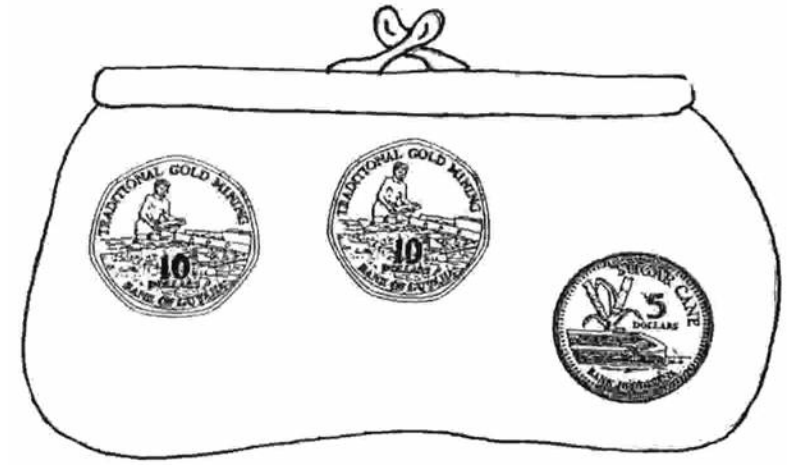

$_____

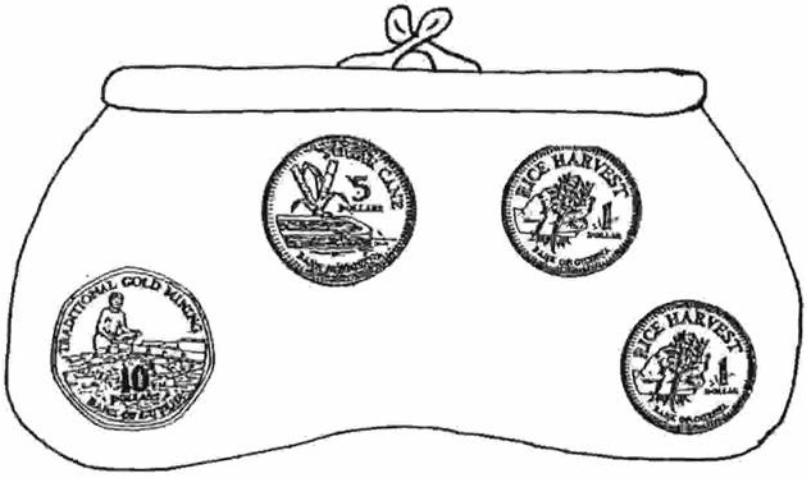

$_____

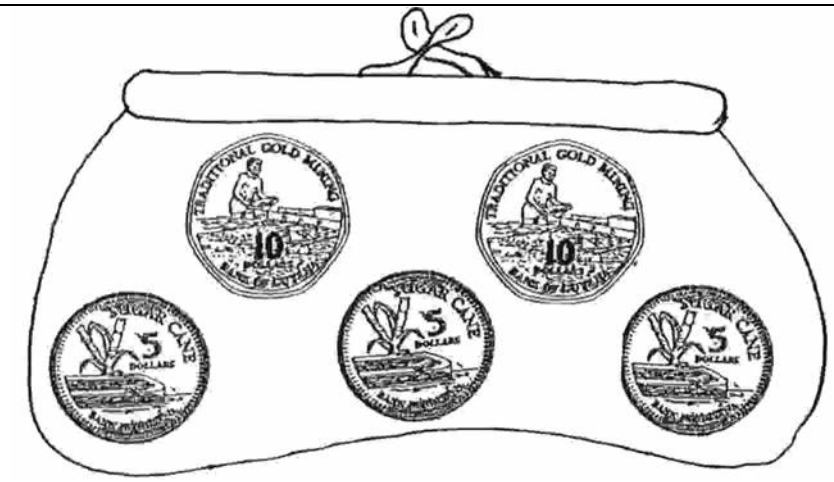

$_____

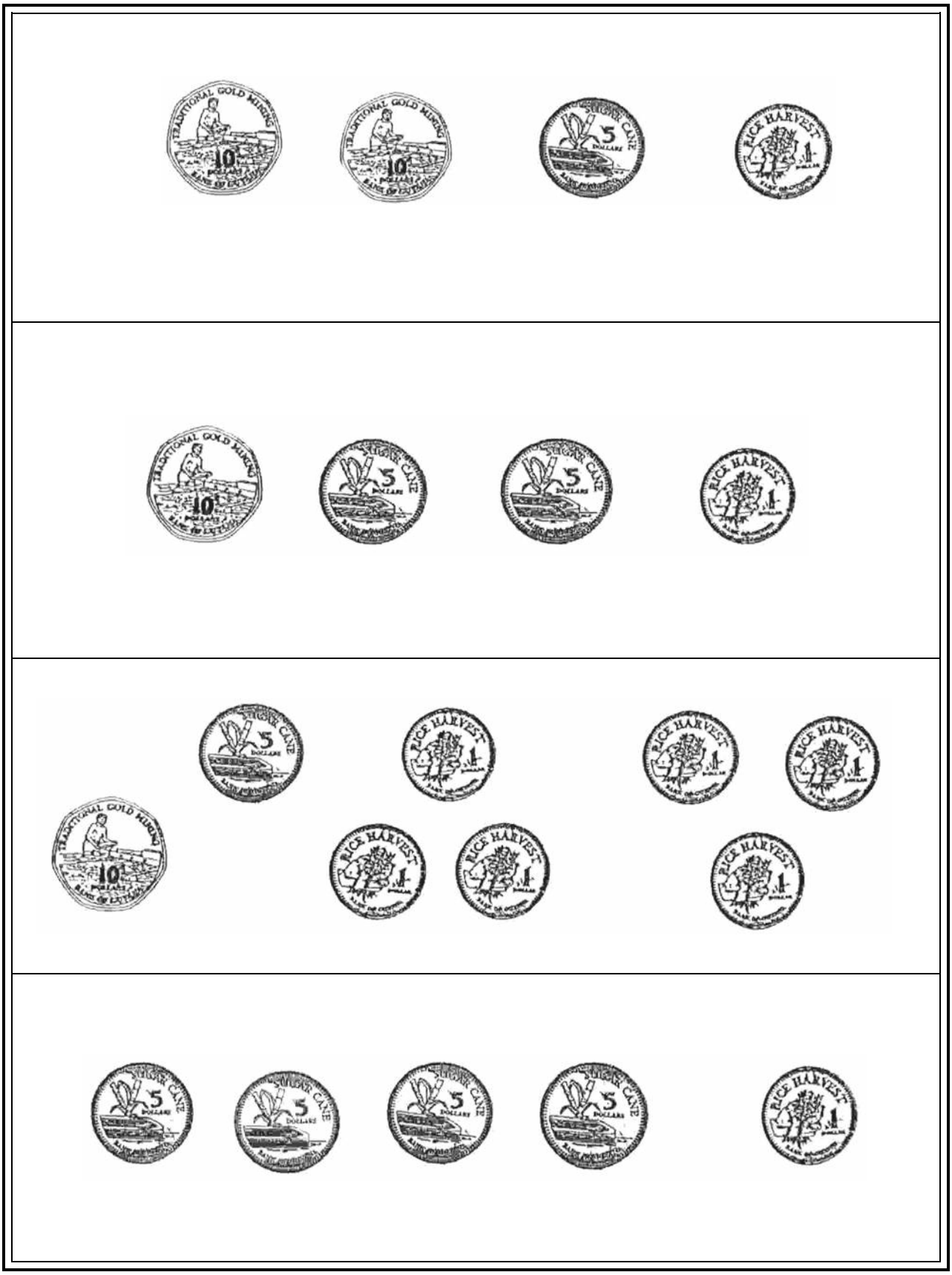
TRADITIONAL GOLD MINING
10
DOLLARS
BANK OF ETHIOPIA
SUGAR CANE
5
DOLLARS
RICE HARVEST
1
DOLLAR

NAME _____ **LESSON** **73**

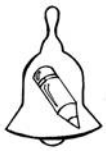 10 20 30 40 50 60 70 80 90	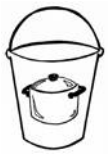 _____	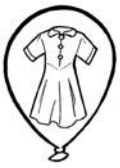 50 51 52 53 54 55 56 57 58 59
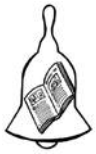 10 20 30 40 50 60 70 80 90	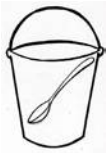 _____	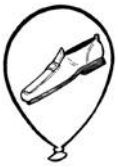 50 51 52 53 54 55 56 57 58 59
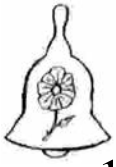 10 20 30 40 50 60 70 80 90	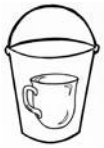 _____	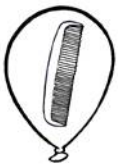 50 51 52 53 54 55 56 57 58 59

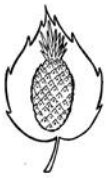

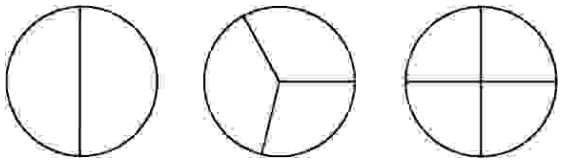

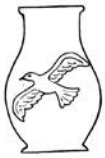

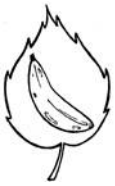

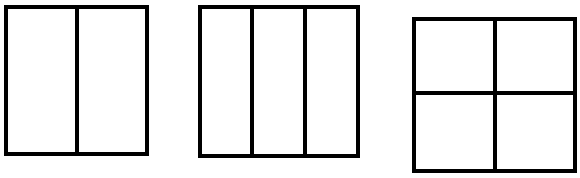

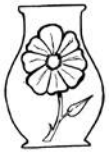

2
- 1

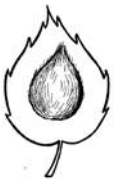

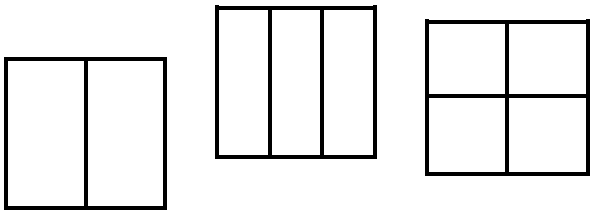

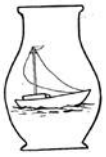

3
- 2

4
- 3

NAME _____ LESSON **73**

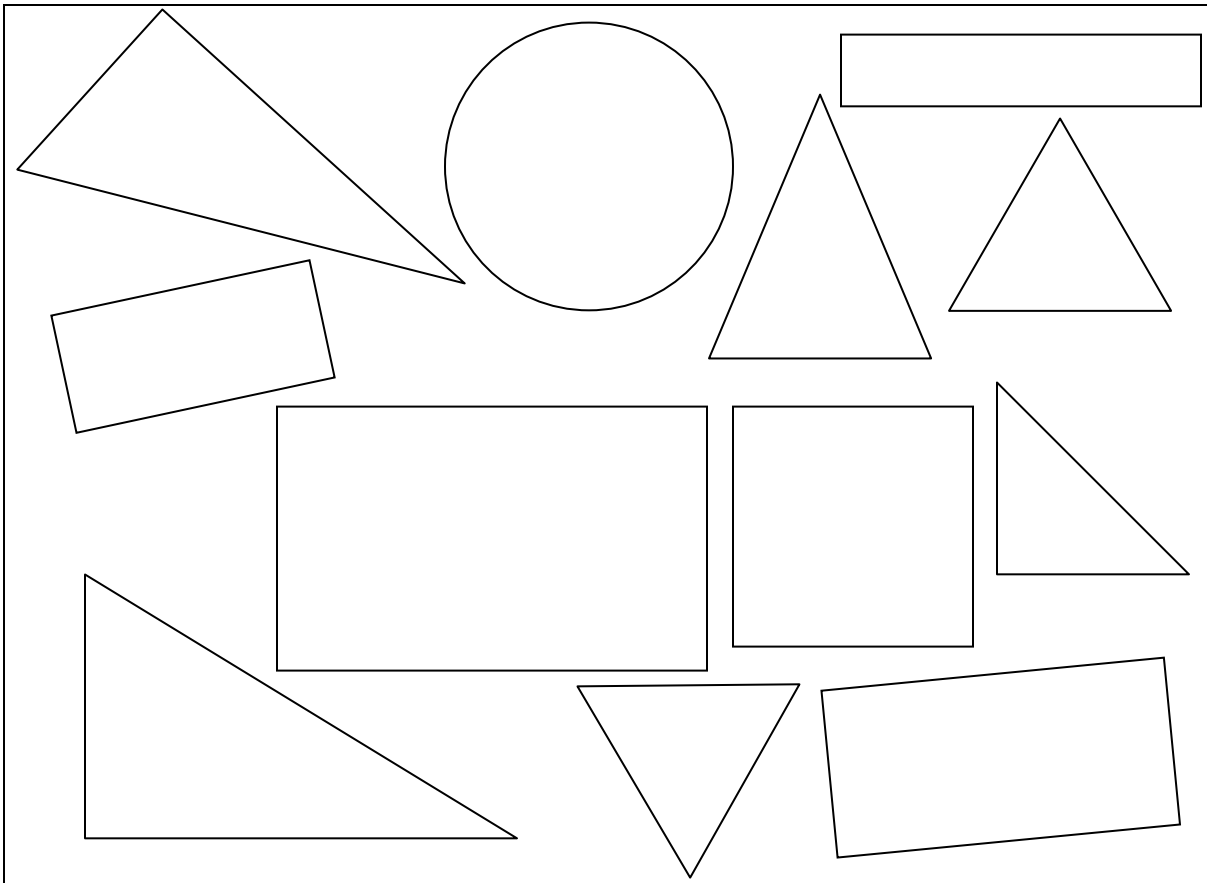

_____

_____

_____

NAME_____ LESSON **74**

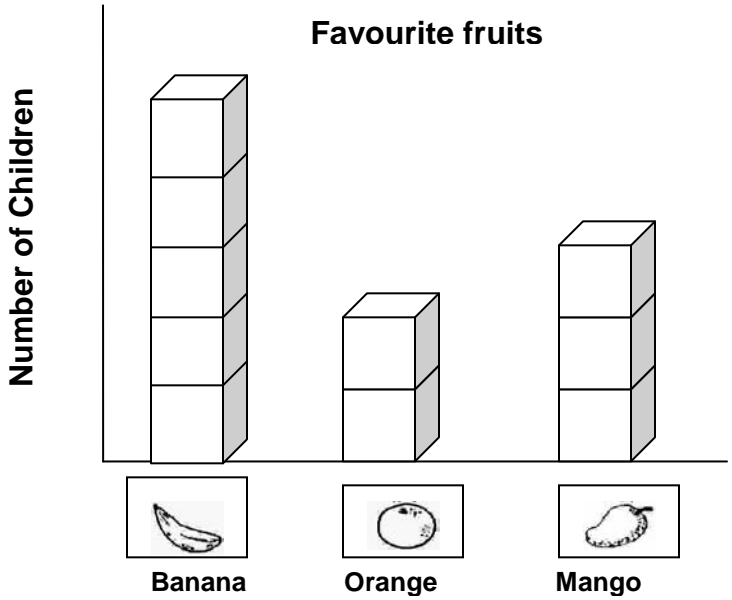

This graph shows the favourite fruits of a group of children.

How many children like Oranges? _____

Which fruit is the most popular? _____

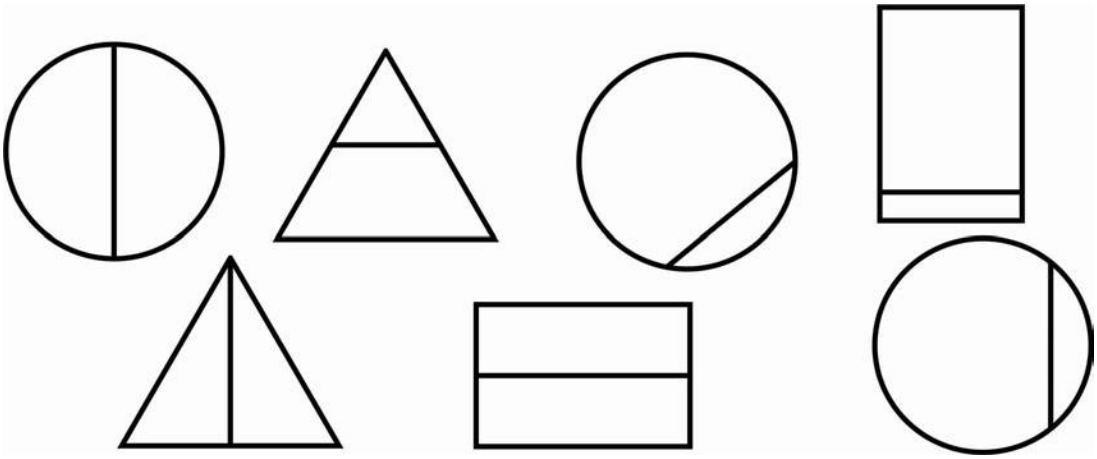

How many children are there altogether? _____

NAME_____ LESSON **75**

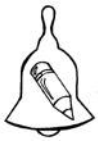 60 61 62 63 64 65 66 67 68 69	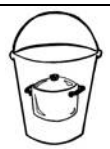 _____
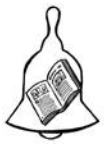 60 61 62 63 64 65 66 67 68 69	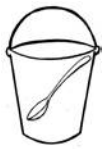 _____
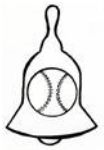 60 61 62 63 64 65 66 67 68 69	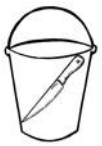 _____
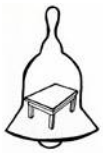 60 61 62 63 64 65 66 67 68 69	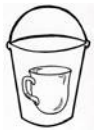 _____

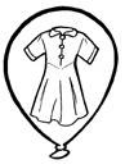

_____

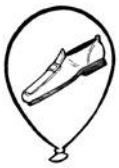

_____

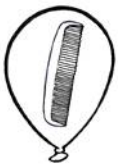

_____

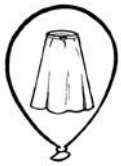

_____

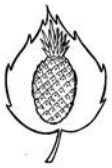

_____

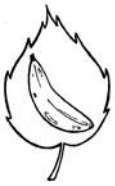

_____

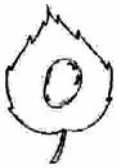

_____

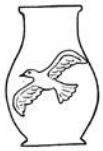

1 2 3 ___ 5

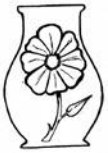

1 2 ___ 4 ___

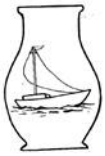

6 ___ 8 ___ 10

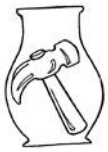

6 7 ___ 9 ___

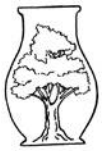

___ 7 ___ 9 ___

NAME_____ **LESSON** **76**

_____	41 42 45	_____	○○○○○○ _____
_____	7 9 12	_____	29 24 25
_____	18 27 45	3 5 9	$ _____
_____	17 29 32	_____	33 73 90
_____	6 19 65	_____	45 44 55

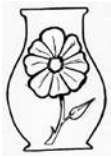 2 - 1	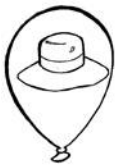 2 - 1 4 - 3	43 44 ___
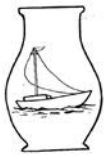 3 - 1	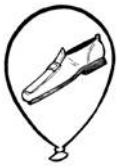 5 - 2 6 - 3	2 3 ___
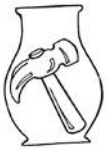 4 - 1		40 ___ 42
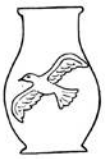 5 - 1	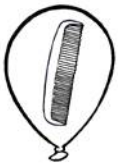 6 - 2 4 - 2	11 ___ 13
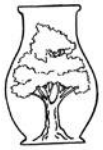 6 - 1		

NAME_____ LESSON **76**

52 45 3 24 6 29

13 10 58 67 1 36

22 30 2 32 65 41 18

21 37 14 69 23

50 27 64 59 12

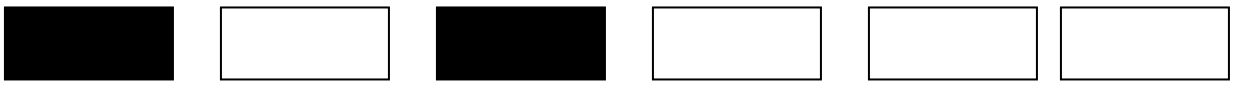

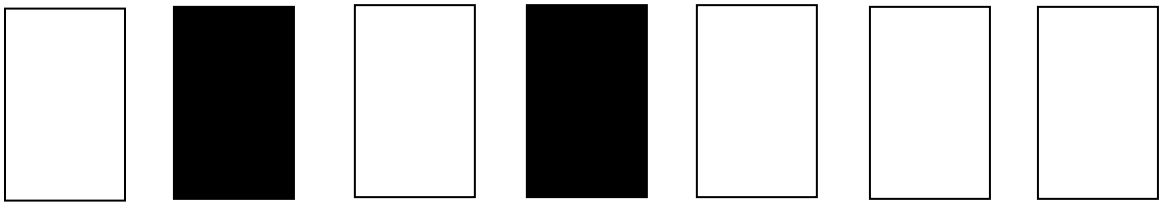

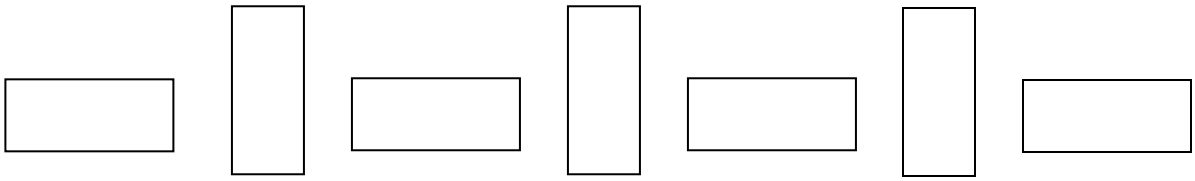

NAME_____ REVIEW - WEEK 19

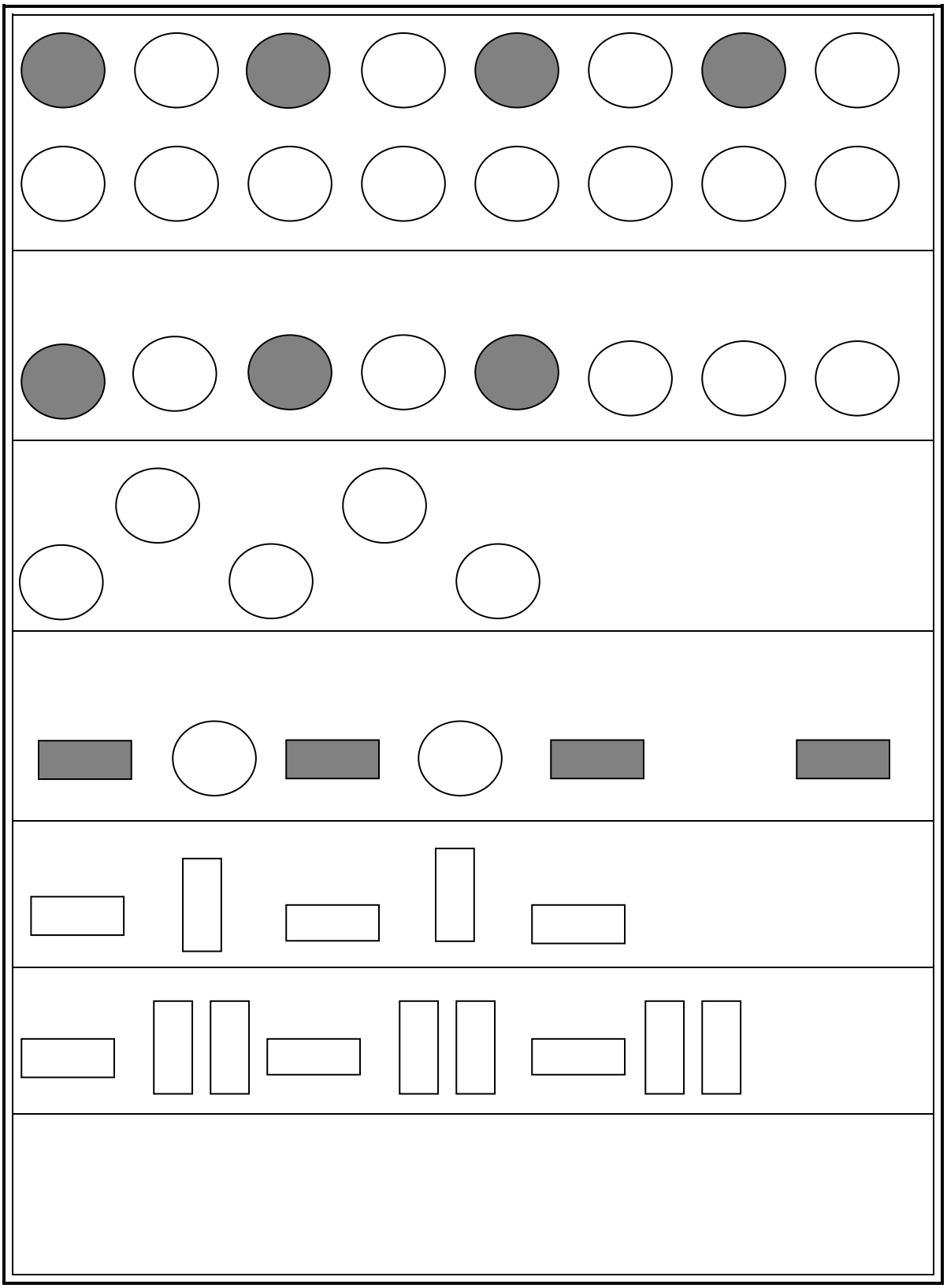

NAME_____ **LESSON** **77**

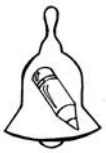 2 - 1	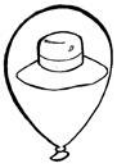 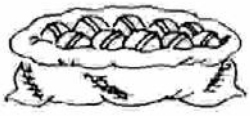 _____
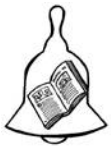 2 + 2	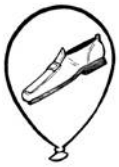 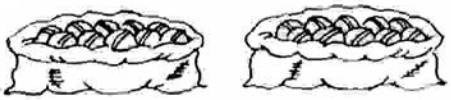 _____
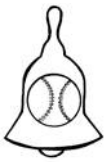 3 - 2	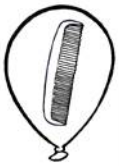 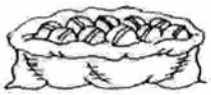 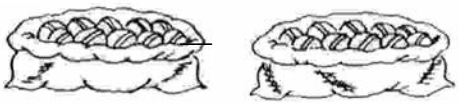 _____
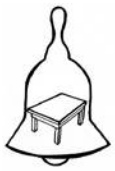 4 - 2	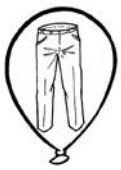 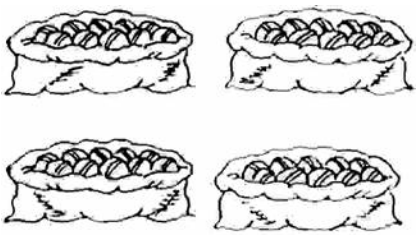 _____

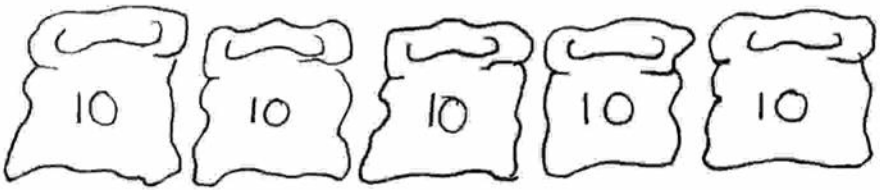
10
10
10
10
10

_____

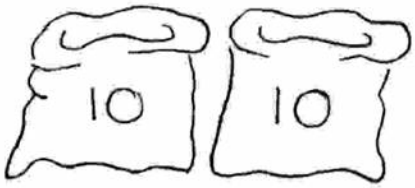
10
10

_____

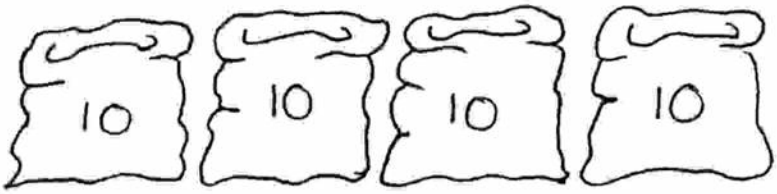
10
10
10
10

_____

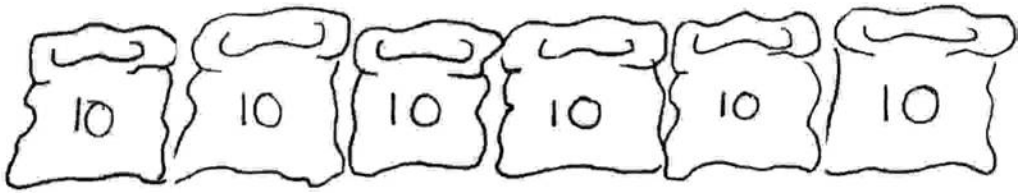
10
10
10
10
10
10

_____

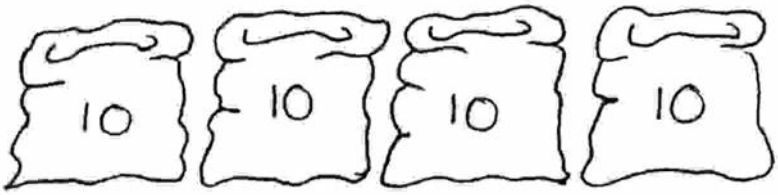
10
10
10
10

_____

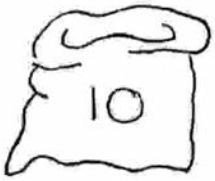
10

_____

NAME_____ LESSON **78**

January 2007

Sun	Mon	Tue	Wed	Thu	Fri	Sat
	1	2	3	4	5	6
7	8	9	10	11	12	13
14	15	16	17	18	19	20
21	22	23	24	25	26	27
28	29	30	31			

February 2007

Sun	Mon	Tue	Wed	Thu	Fri	Sat
				1	2	3
4	5	6	7	8	9	10
11	12	13	14	15	16	17
18	19	20	21	22	23	24
25	26	27	28			

March 2007

Sun	Mon	Tue	Wed	Thu	Fri	Sat
				1	2	3
4	5	6	7	8	9	10
11	12	13	14	15	16	17
18	19	20	21	22	23	24
25	26	27	28	29	30	31

April 2007

Sun	Mon	Tue	Wed	Thu	Fri	Sat
1	2	3	4	5	6	7
8	9	10	11	12	13	14
15	16	17	18	19	20	21
22	23	24	25	26	27	28
29	30					

May 2007

Sun	Mon	Tue	Wed	Thu	Fri	Sat
		1	2	3	4	5
6	7	8	9	10	11	12
13	14	15	16	17	18	19
20	21	22	23	24	25	26
27	28	29	30	31		

June 2007

Sun	Mon	Tue	Wed	Thu	Fri	Sat
					1	2
3	4	5	6	7	8	9
10	11	12	13	14	15	16
17	18	19	20	21	22	23
24	25	26	27	28	29	30

July 2007

Sun	Mon	Tue	Wed	Thu	Fri	Sat
1	2	3	4	5	6	7
8	9	10	11	12	13	14
15	16	17	18	19	20	21
22	23	24	25	26	27	28
29	30	31				

August 2007

Sun	Mon	Tue	Wed	Thu	Fri	Sat
			1	2	3	4
5	6	7	8	9	10	11
12	13	14	15	16	17	18
19	20	21	22	23	24	25
26	27	28	29	30	31	

September 2007

Sun	Mon	Tue	Wed	Thu	Fri	Sat
						1
2	3	4	5	6	7	8
9	10	11	12	13	14	15
16	17	18	19	20	21	22
23	24	25	26	27	28	29
30						

October 2007

Sun	Mon	Tue	Wed	Thu	Fri	Sat
	1	2	3	4	5	6
7	8	9	10	11	12	13
14	15	16	17	18	19	20
21	22	23	24	25	26	27
28	29	30	31			

November 2007

Sun	Mon	Tue	Wed	Thu	Fri	Sat
				1	2	3
4	5	6	7	8	9	10
11	12	13	14	15	16	17
18	19	20	21	22	23	24
25	26	27	28	29	30	

December 2007

Sun	Mon	Tue	Wed	Thu	Fri	Sat
1	2	3	4	5	6	7
8	9	10	11	12	13	14
15	16	17	18	19	20	21
22	23	24	25	26	27	28
29	30	31				

NAME_____ **LESSON** **79**

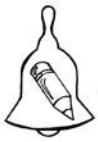

70 71 72

73 74 75

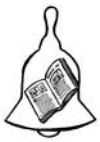

70 71 72

73 74 75

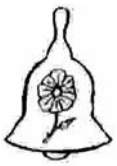

70 71 72

73 74 75

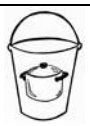

3
+ 4

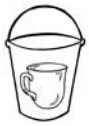

6
+ 5

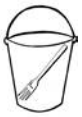

5
- 4

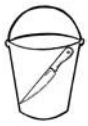

8
- 6

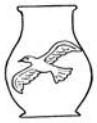

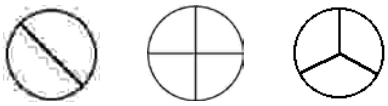

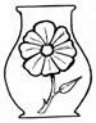

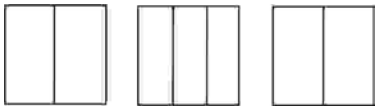

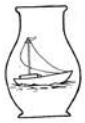

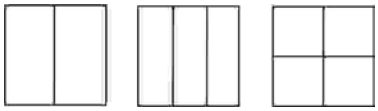

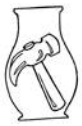

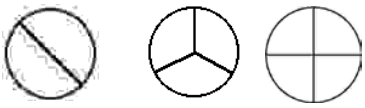

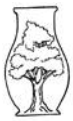

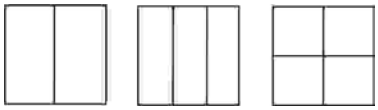

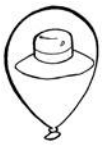 _____	5 - 4
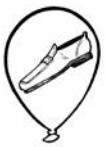 _____	5 - 2
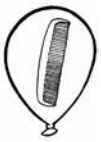 _____	5 - 3
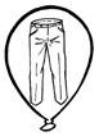 _____	5 - 1
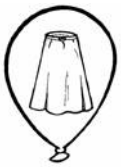 _____	5 - 0

NAME_____ LESSON **80**

_____	_____	41 44 45
_____	_____	50 55 57
_____	_____	70 72 76
_____	_____	65 67 69

_____	_____	2 + 1 3 - 1
_____	_____	2 + 2 4 - 2
_____	_____	2 + 3 3 - 2
_____	_____	4 + 2 3 - 3

NAME_____ LESSON **80**

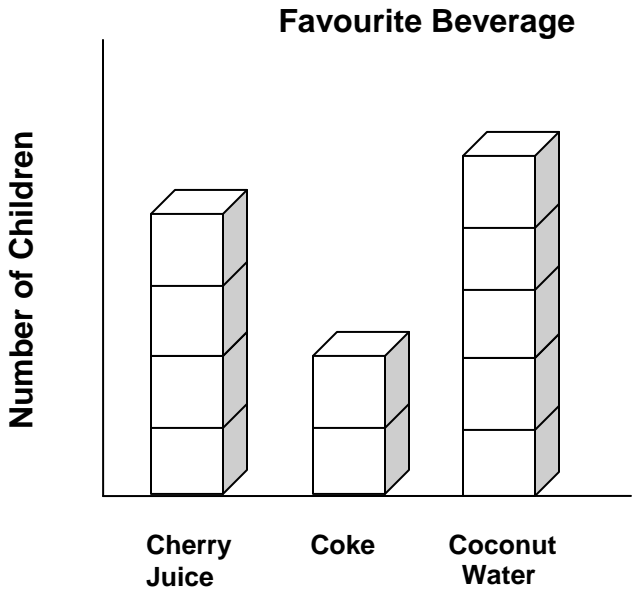

This graph shows the number of children that like to drink cherry juice, coke or coconut water.

How many children like cherry juice? _____

Which drink is the most popular? _____

How many more children like cherry juice than coke? _____

How many children are there altogether? _____

NAME_____ REVIEW - WEEK **20**

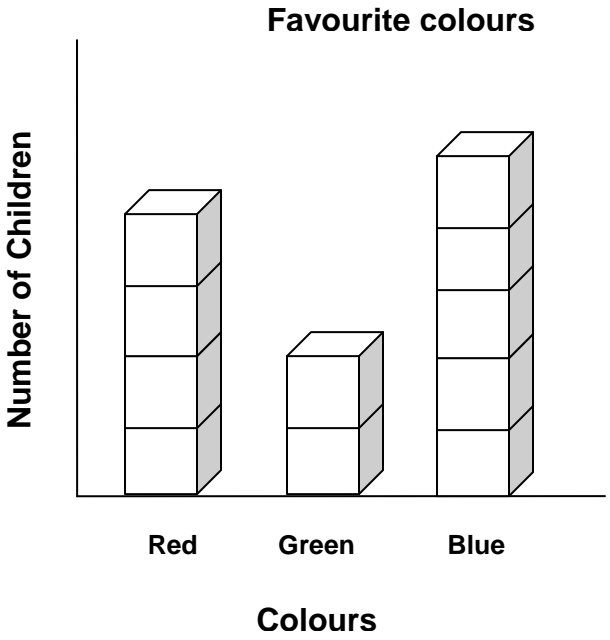

This graph shows the favourite colours of a group of children.

Which colour is the most popular? _____

How many children like red the best? _____

How many more children like blue than red? _____

How many children are there altogether? _____

Which is your favourite colour? _____

NAME_____ LESSON **81**

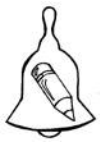 80 81 82 83 84 85 86 87 88 89	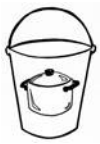 3 2 + 2 - 1	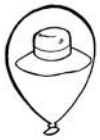 80 81 82 83 84 85 86 87 88 89
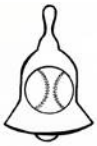 80 81 82 83 84 85 86 87 88 89	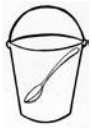 3 4 + 1 - 2	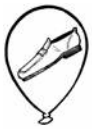 80 81 82 83 84 85 86 87 88 89
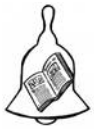 80 81 82 83 84 85 86 87 88 89	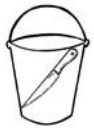 5 5 + 4 - 1	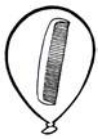 80 81 82 83 84 85 86 87 88 89
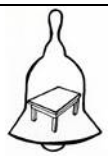 80 81 82 83 84 85 86 87 88 89	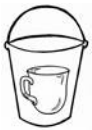 4 6 + 3 - 5	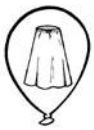 80 81 82 83 84 85 86 87 88 89
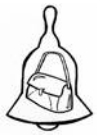 80 81 82 83 84 85 86 87 88 89	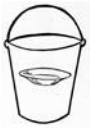 8 7 - 6 + 2	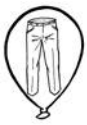 80 81 82 83 84 85 86 87 88 89

_____	10 11 ____ 13 14
_____	
	12 15 18
39 _____	20 21 22 23 24 25
_____	_____

NAME_____ LESSON **81**

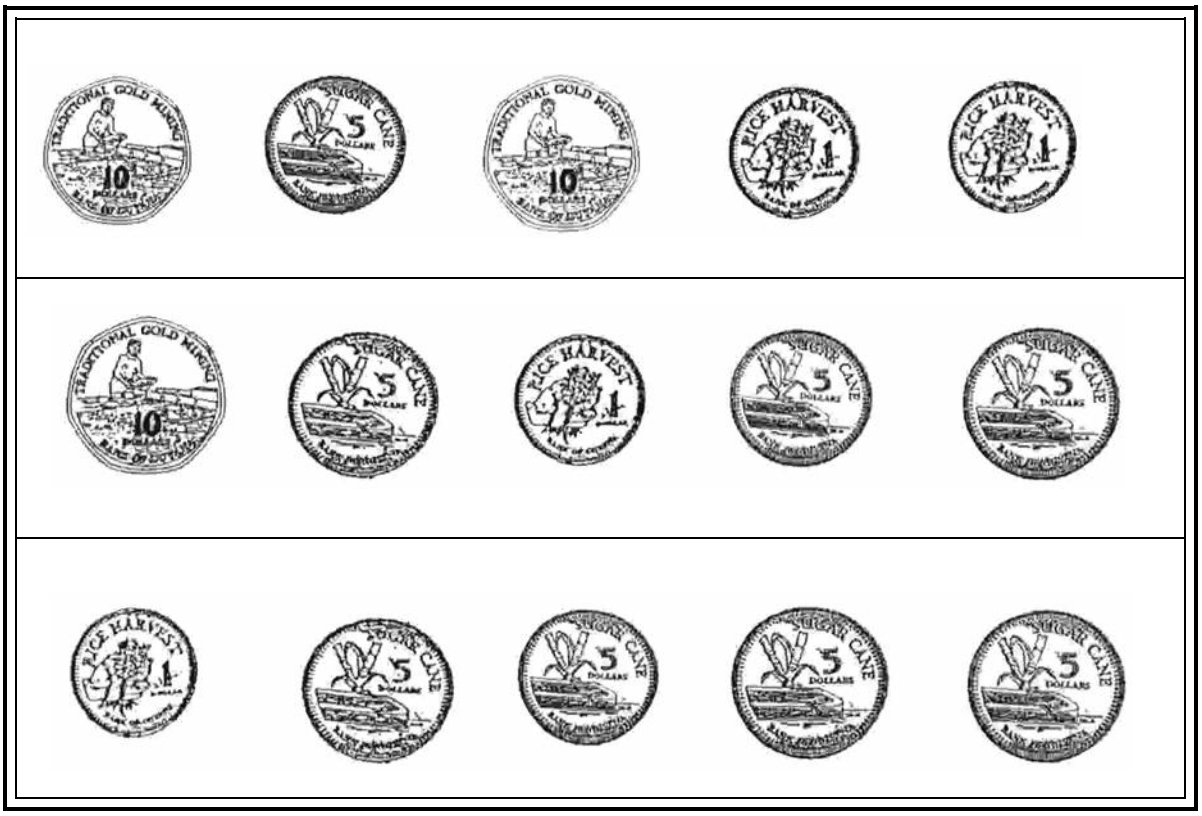

10	20	30		50		70			100

5 + 2	7 - 3	5 + 3
8 - 2	7 + 2	5 + 1

NAME_____ **LESSON** **83**

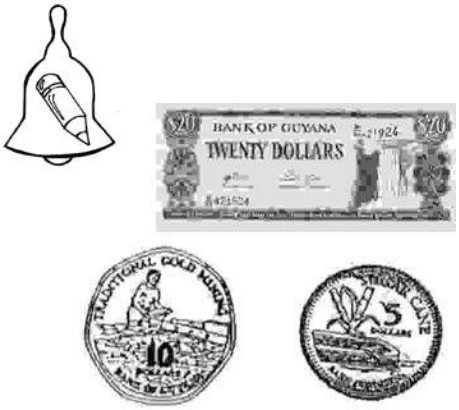

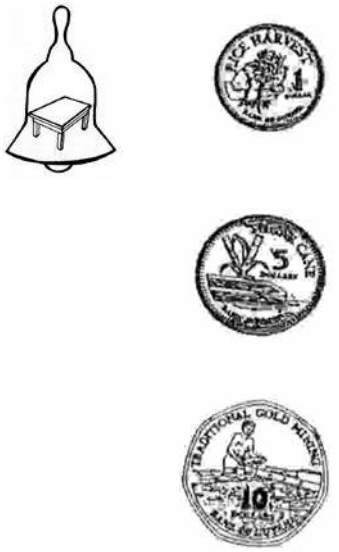

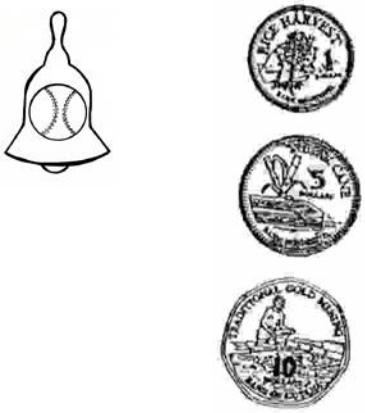

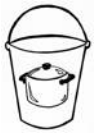

_____

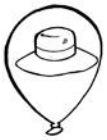

90 91 92 93 94
95 96 97 98 99

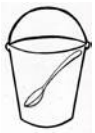

_____

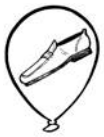

90 91 92 93 94
95 96 97 98 99

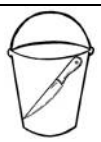

_____

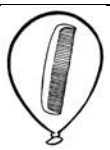

90 91 92 93 94
95 96 97 98 99

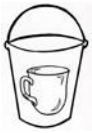

_____

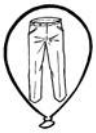

90 91 92 93 94
95 96 97 98 99

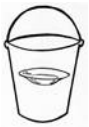

_____

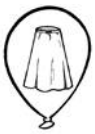

90 91 92 93 94
95 96 97 98 99

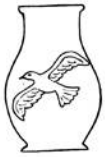 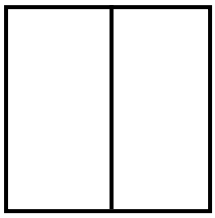	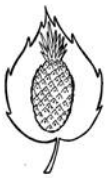 4 -4
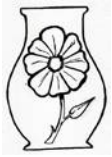 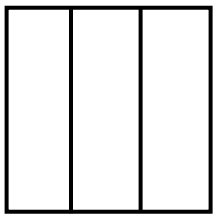	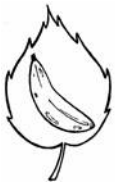 4 -3
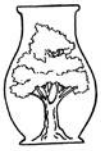 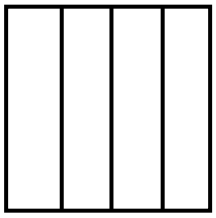	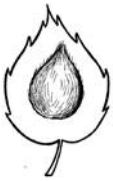 4 -2
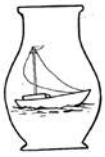 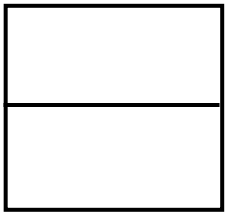	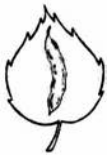 4 -1
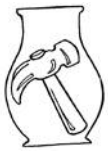 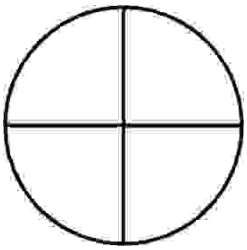	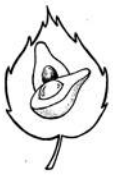 4 -4

NAME_____ LESSON **83**

0	1	2	3	4	5	6	7	8
10	11	12	13	14	15	16	17	18
20	21	22	23	24	25	26	27	28
30	31	32	33	34	35	36	37	38
40	41	42	43	44	45	46	47	48
50	51	52	53	54	55	56	57	58
60	61	62	63	64	65	66	67	68
70	71	72	73	74	75	76	77	78
80	81	82	83	84	85	86	87	88
90	91	92	93	94	95	96	98	99

5 - 1
7 - 3
5 - 2
7 - 1

NAME_____ LESSON **84**

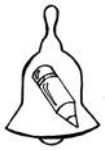 95 96 97 98	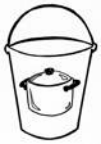 2 + 1 = 3	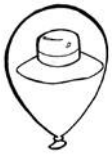 _____
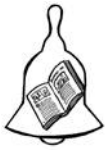 50 51 52 53	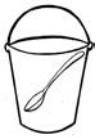 2 + 2 = ___	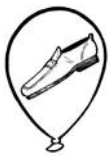 _____
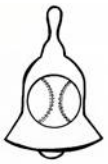 70 71 72 73	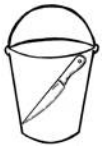 1 + 3 = ___	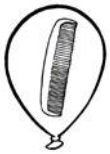 _____
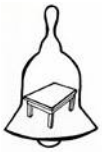 85 86 87 88	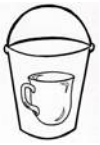 1 + 1 = ___	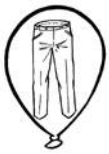 _____

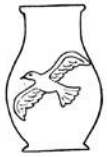

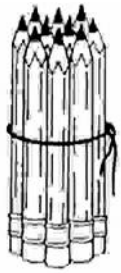

_____

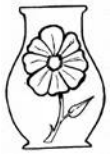

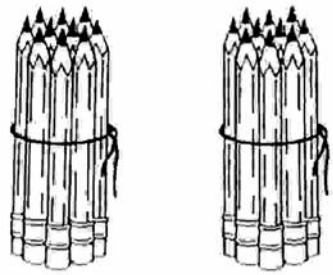

_____

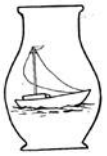

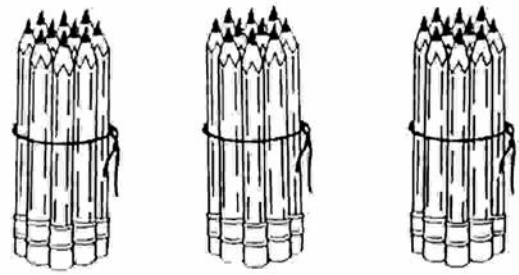

_____

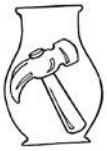

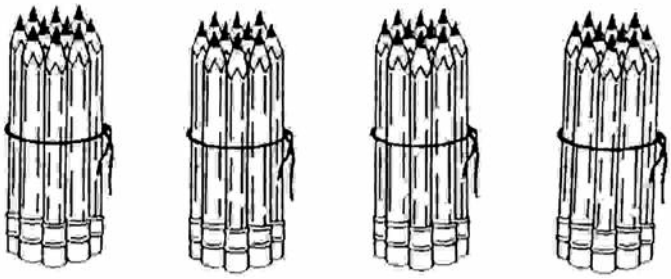

_____

NAME_____ REVIEW - WEEK 21

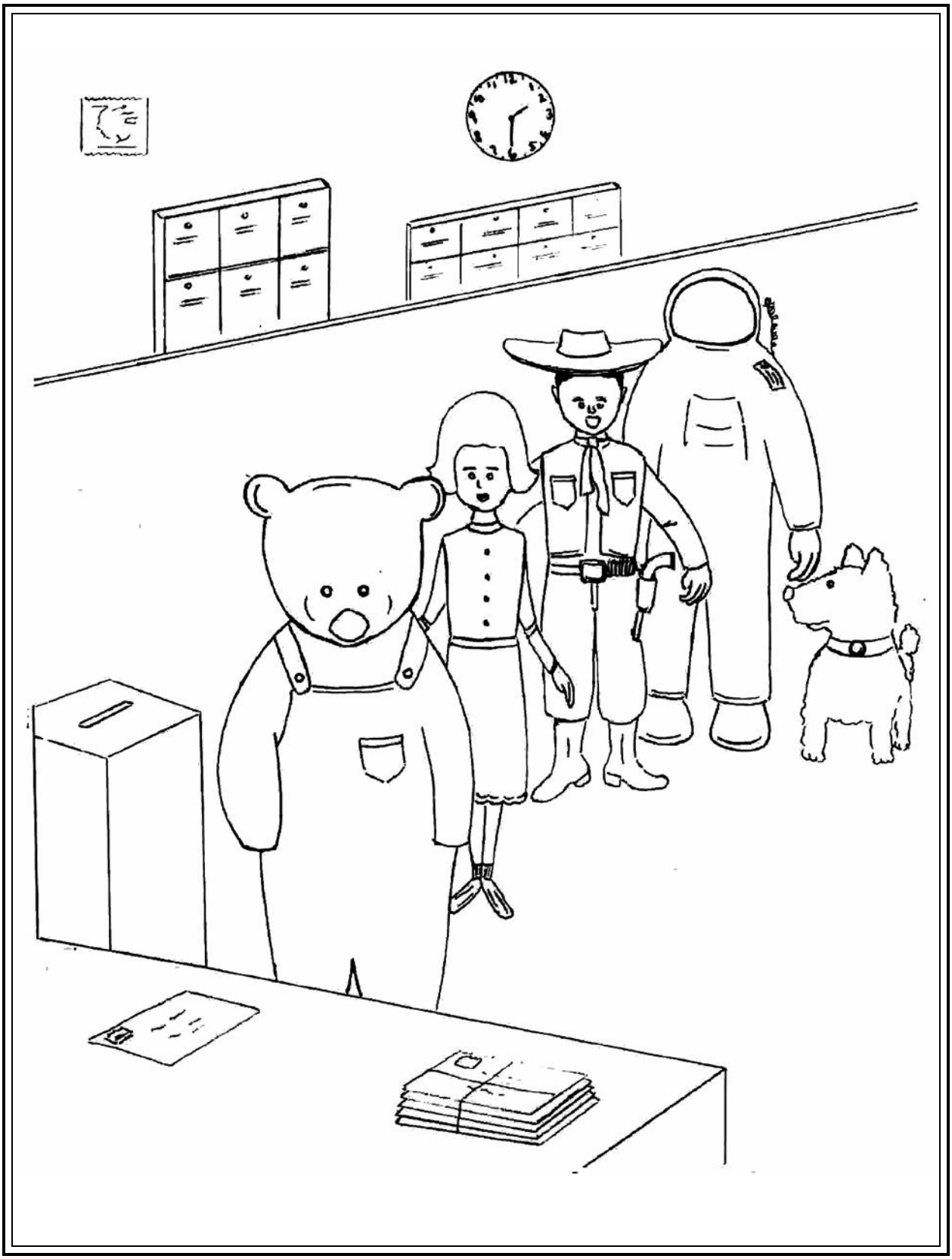

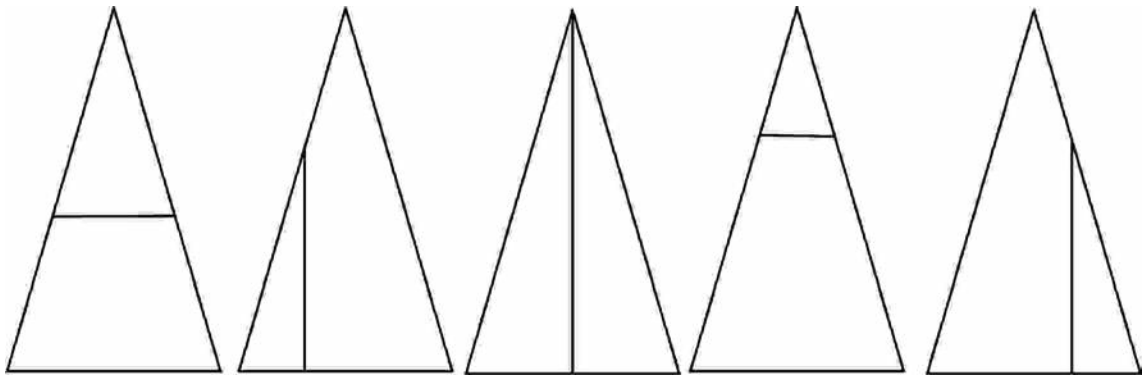

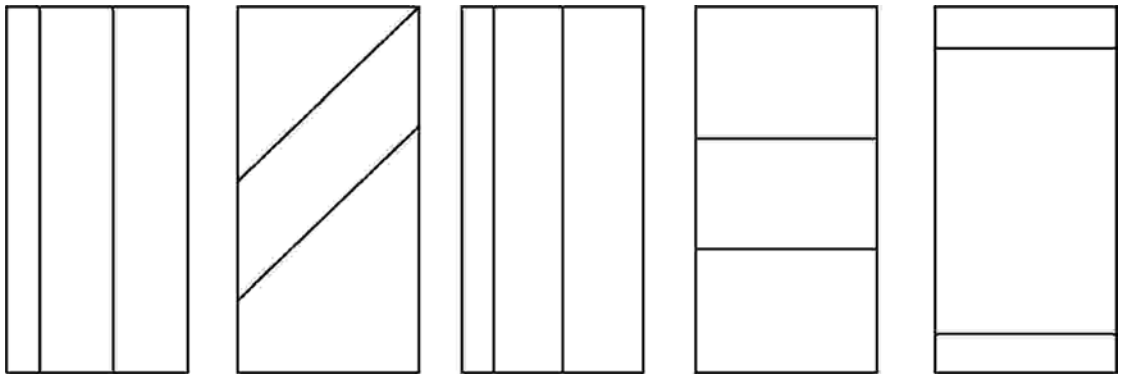

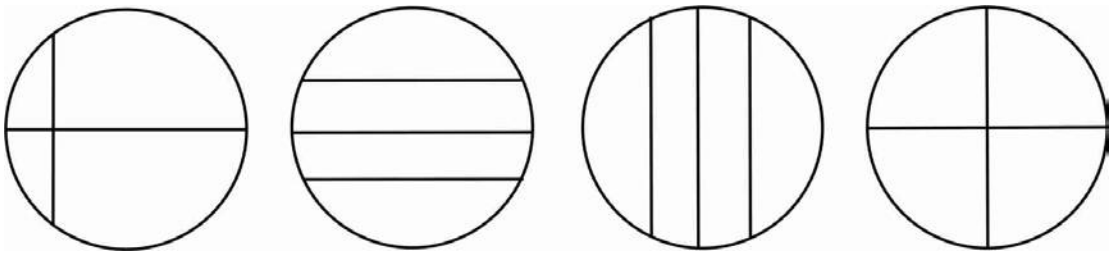

NAME _____ LESSON **85**

_____	_____	_____
_____	_____	_____
_____	_____	_____
_____	_____	_____

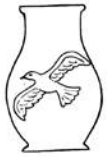 2 + 5 = ____	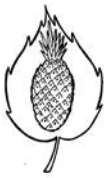 _____
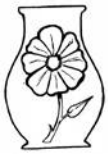 6 + 2 = ____	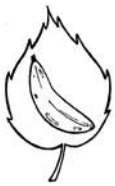 _____
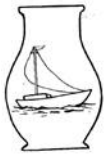 4 + 1 = ____	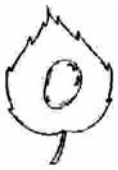 _____
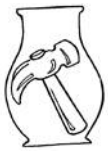 2 + 7 = ____	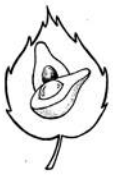 _____
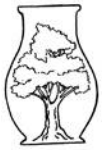 5 + 3 = ____	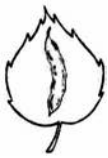 _____

NAME _____ LESSON **85**

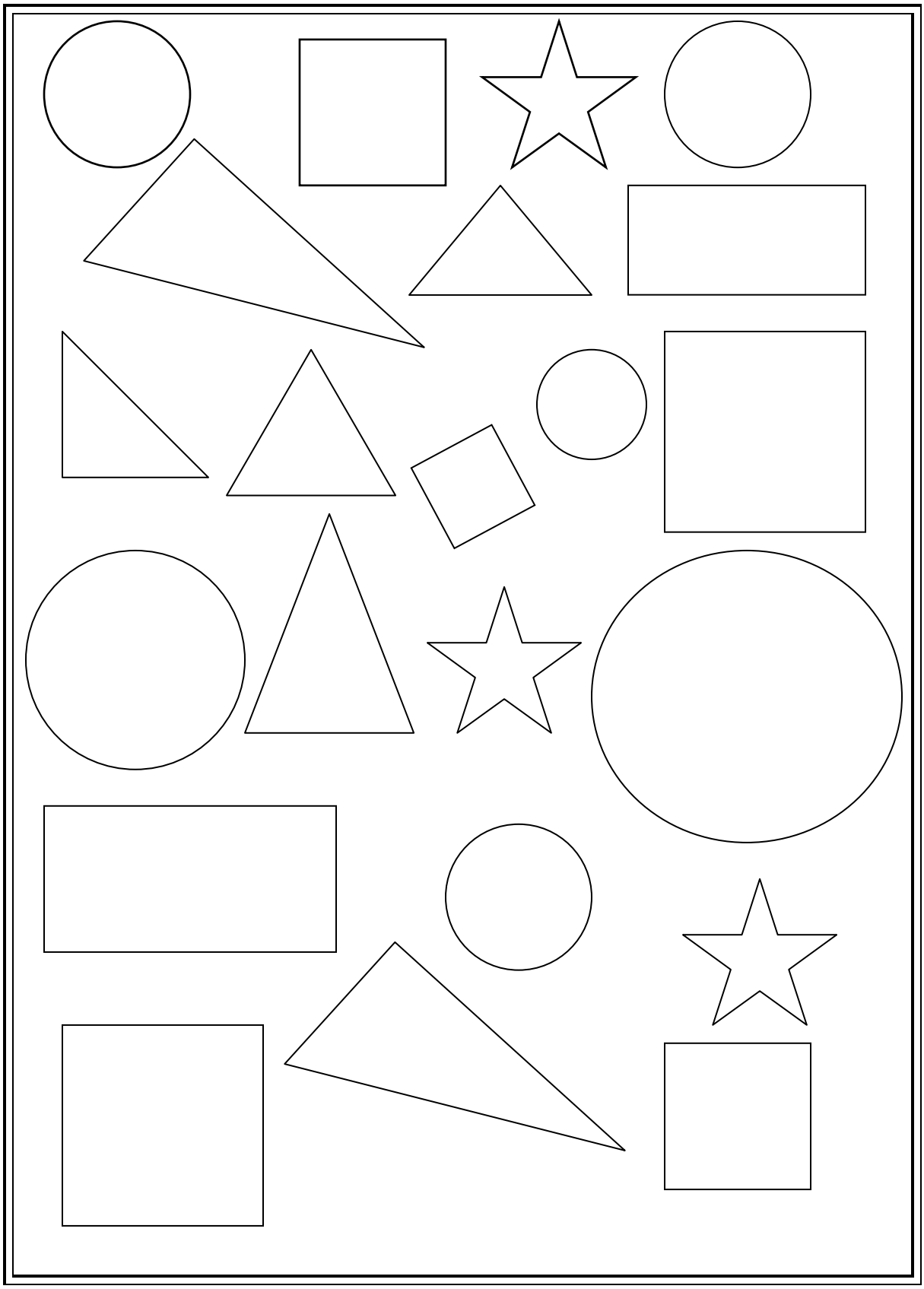

NAME _____ **LESSON** **86**

49 ____	30 40 50	86 93 71 100
_____		83 44 23 72
_____	15 16 19	24 85 36 45
_____		59 49 60 81
_____	_____	91 30 100 55

_____	_____	21 + 1 = _____
_____	_____	43 + 1 = _____
_____	_____	15 + 1 =_____
_____	_____	29 + 1 = _____
_____		

NAME _____ LESSON **87**

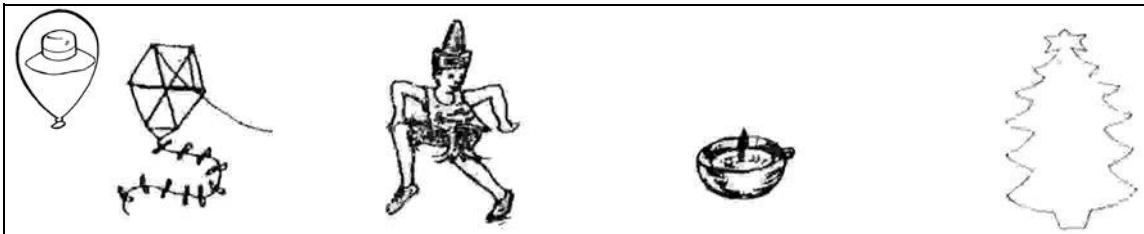

March / April February October / November December

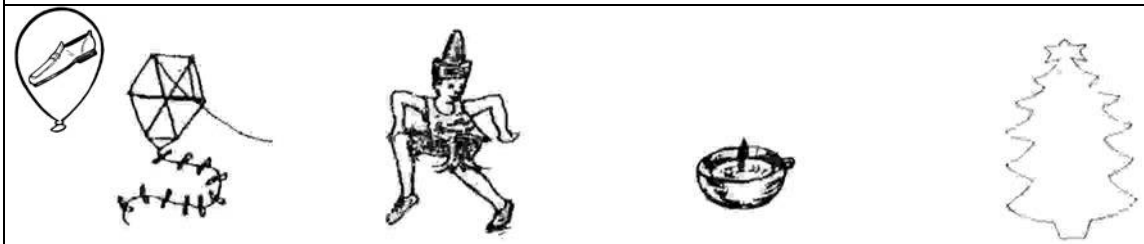

March / April February October / November December

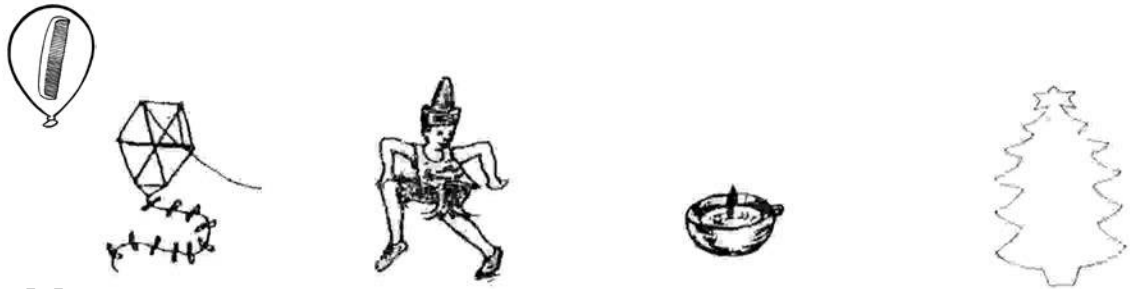

March / April February October / November December

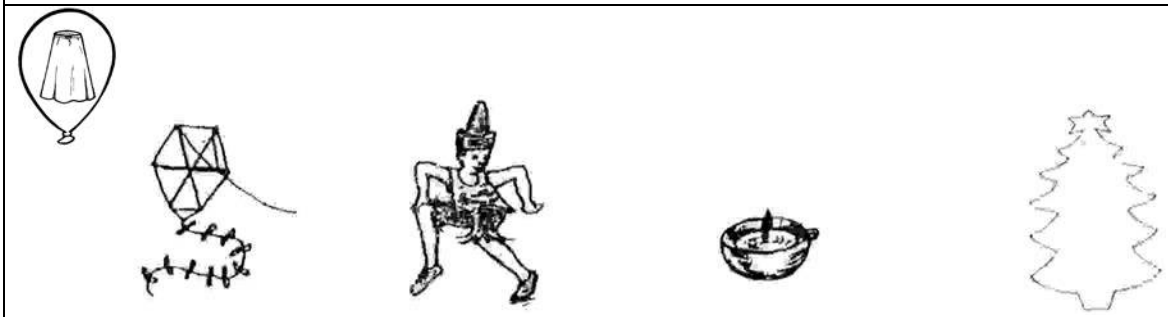

March / April February October / November December

NAME _____ LESSON **88**

_____		29 31 49
_____		61 40 23
_____		100 39 74
		100 94 5

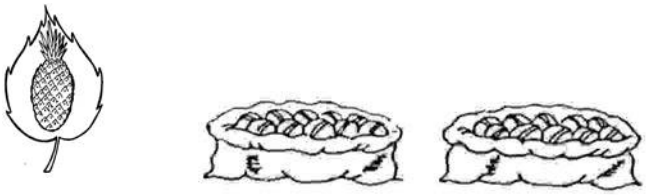

_____

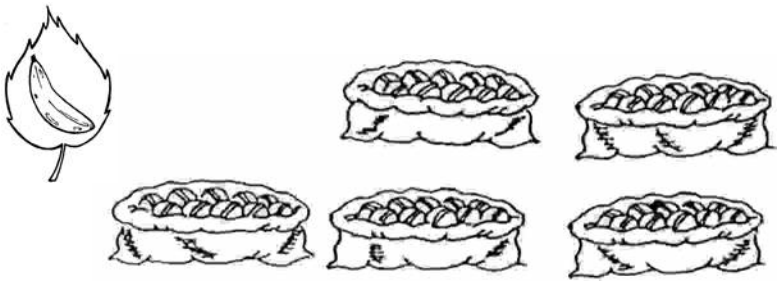

_____

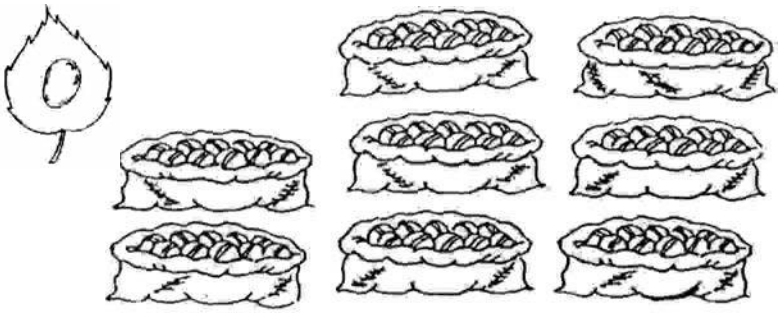

_____

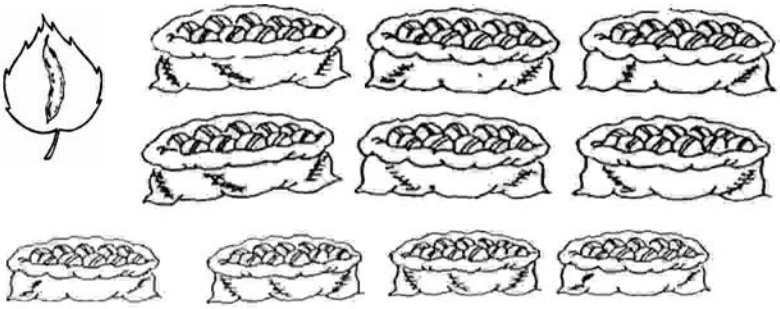

_____

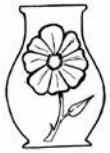

_____

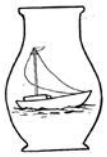

_____

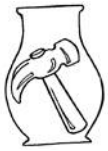

_____

NAME _____ REVIEW - WEEK **22**

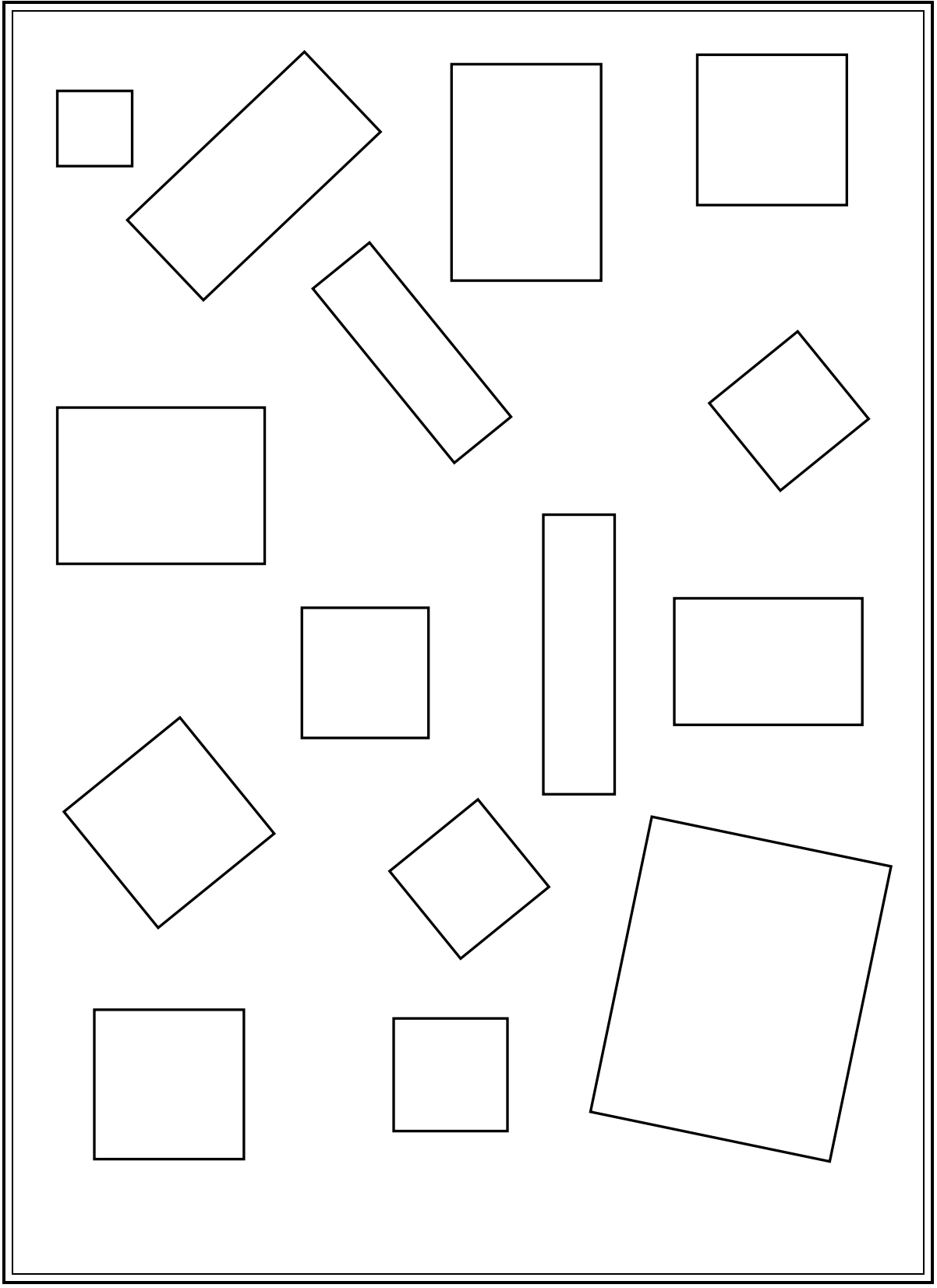

NAME _____ **LESSON** **89**

_____	_____	3 4 +1 2
_____	_____	2 3 +1 4
_____	_____	3 1 +2 7
_____	_____	4 5 +2 1
_____	_____	

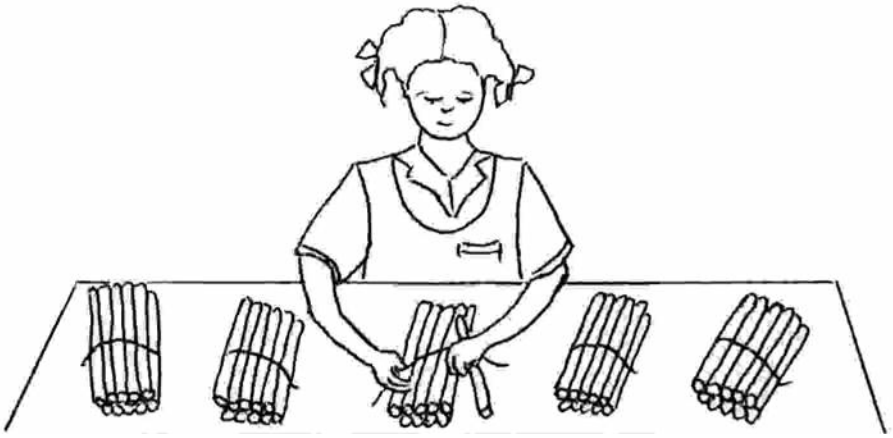

14

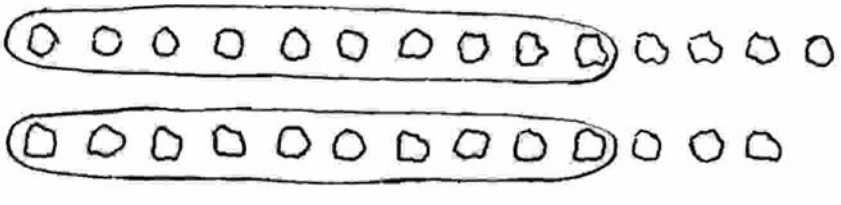

+13

15

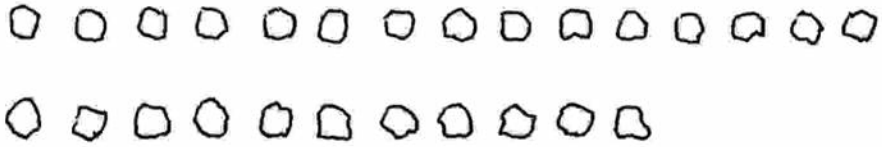

+11

16

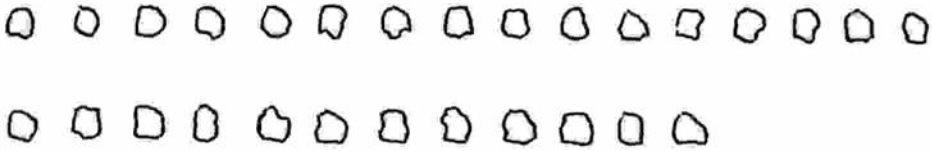

+12

NAME _____ LESSON **90**

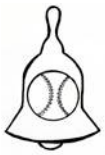 10 + 3 = _____	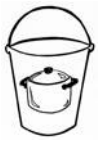 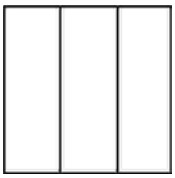
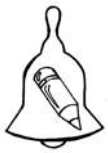 30 + 5 = _____	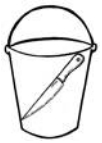 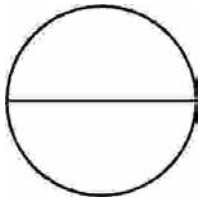
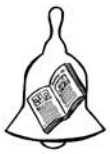 40 + 1 = _____	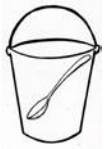 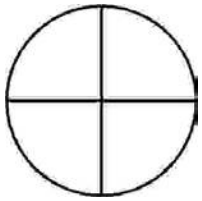
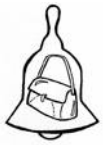 50 + 2 = _____	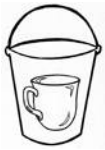 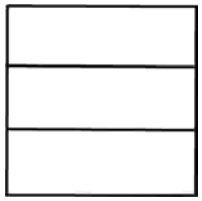

_____	_____	_____
_____	_____	_____
_____	_____	_____
_____	_____	_____

NAME _____ LESSON **90**

_____ 8	14 + 11
_____ 5	
_____ 3	15 + 12
_____ 2	
_____ 9	16 + 13
_____ 6	
_____ 7	17 + 11
_____ 4	

NAME _____ **LESSON** **91**

8 - 5 = ____	_____	40 _____
9 - 8 = ____		22 25 26
7 - 3 = ____	30 39 32	_____
9 - 4 = ____	14 ___ 16	_____ 23
8 - 6 = ____	57 67 77	_____

_____ 8	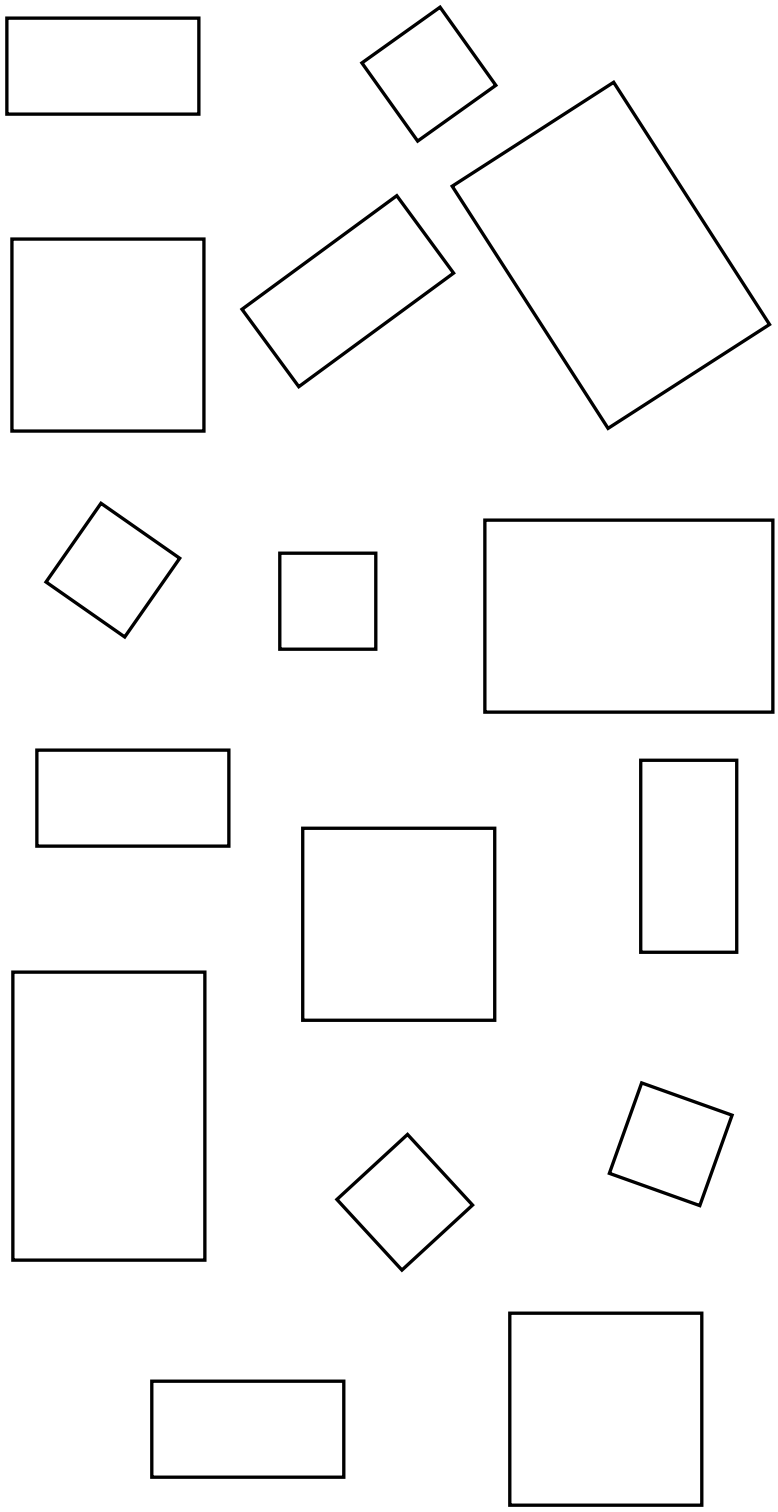
_____ 5	
_____ 3	
_____ 12	
_____ 9	
_____ 6	
_____ 11	
_____ 4	
_____ 10	

NAME _____ LESSON **92**

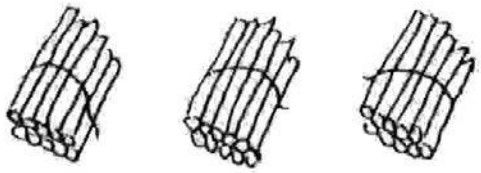

_____

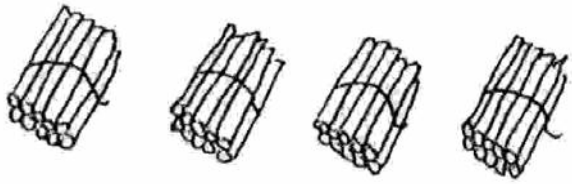

_____

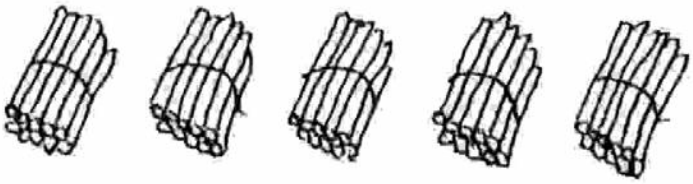

_____

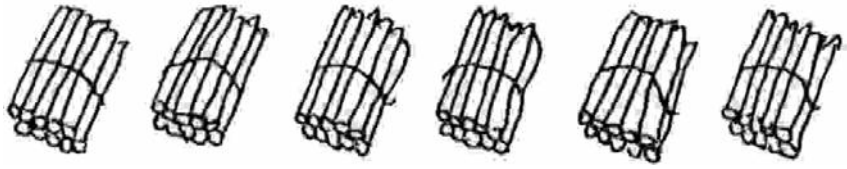

_____

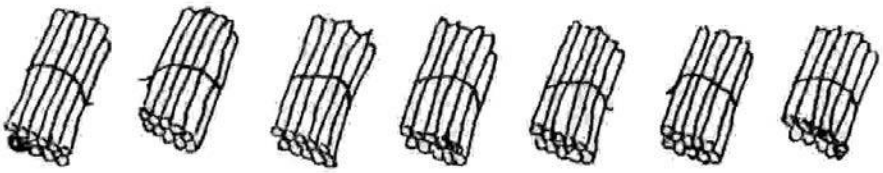

_____

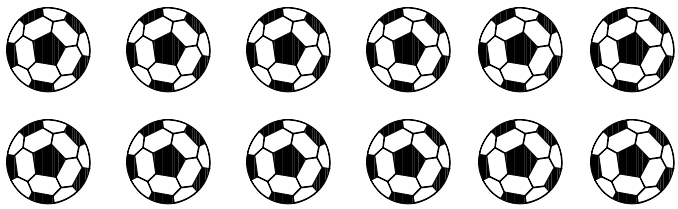

_____

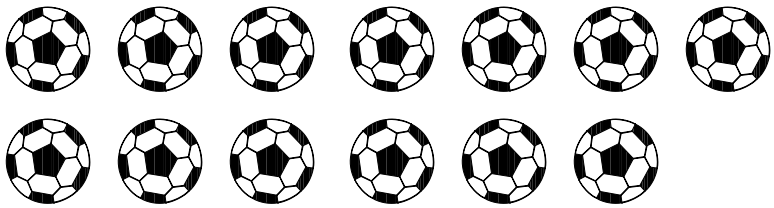

_____

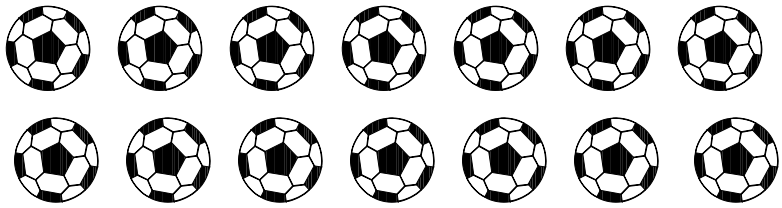

_____

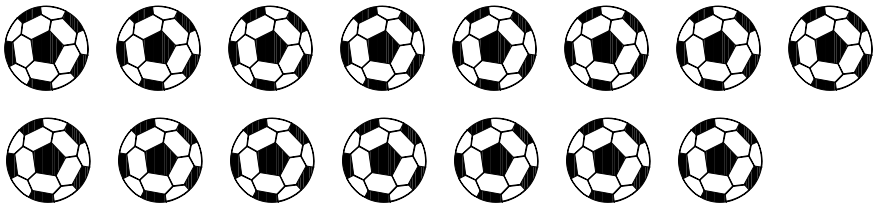

_____

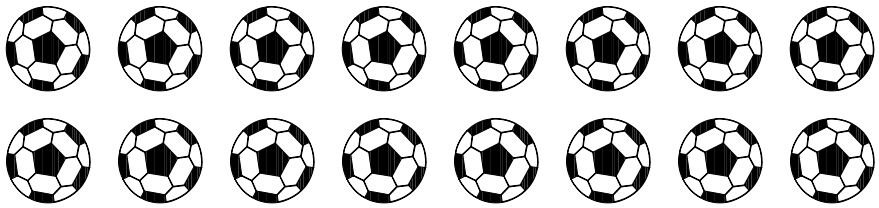

_____

NAME _____ REVIEW – WEEK **23**

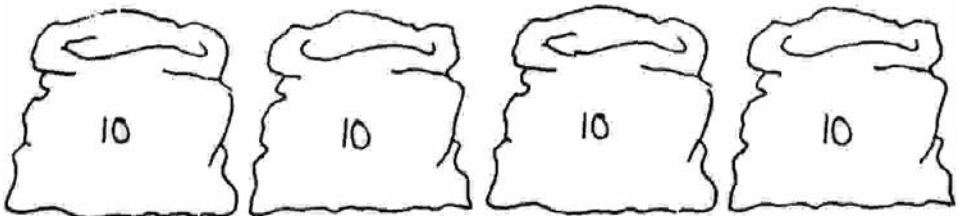

_____

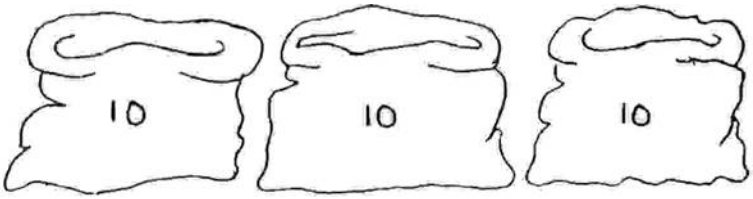

_____

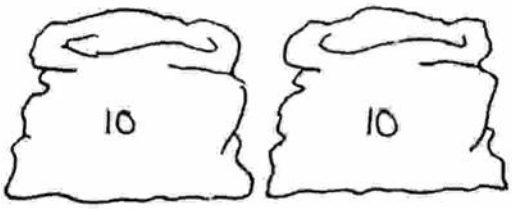

_____

_____	10	_____	6	_____	12
_____	9	_____	5	_____	11

NAME _____ **LESSON** **93**

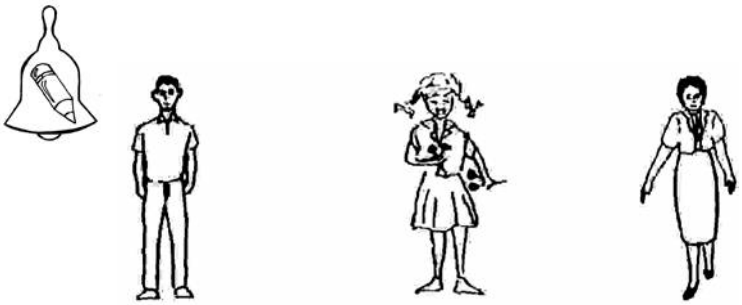	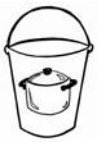 50 53 55
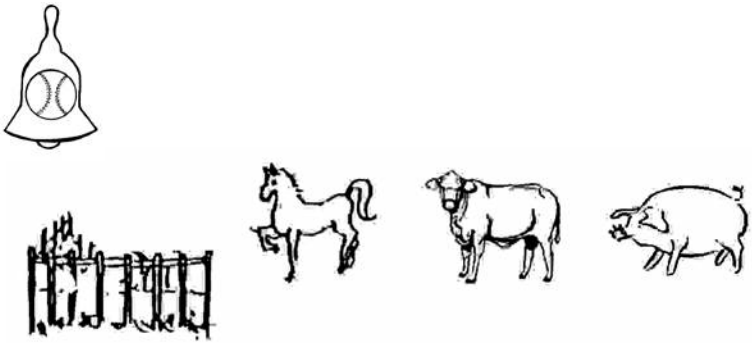	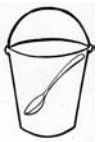 37 38 39
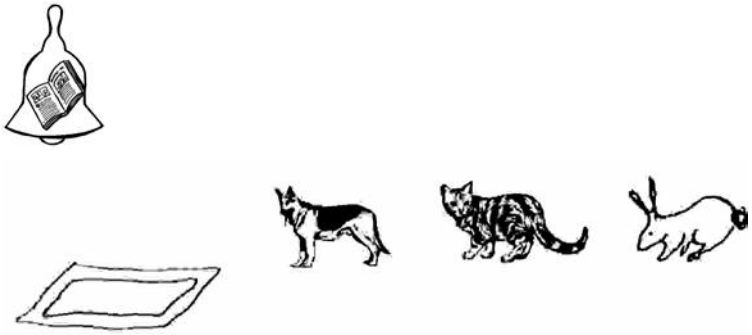	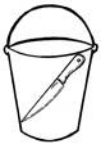 54 57 59
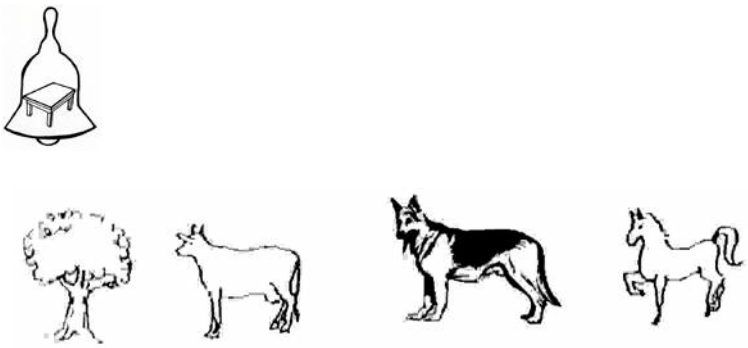	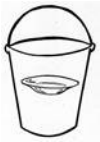 73 75 77

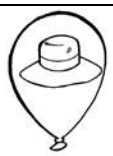

_____

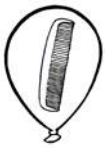

_____

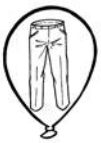

_____

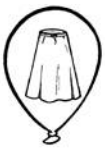

_____

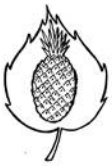

_____

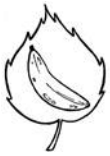

_____

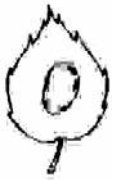

_____

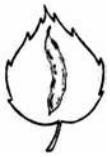

_____

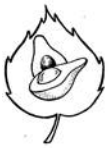

_____

NAME_____ LESSON **93**

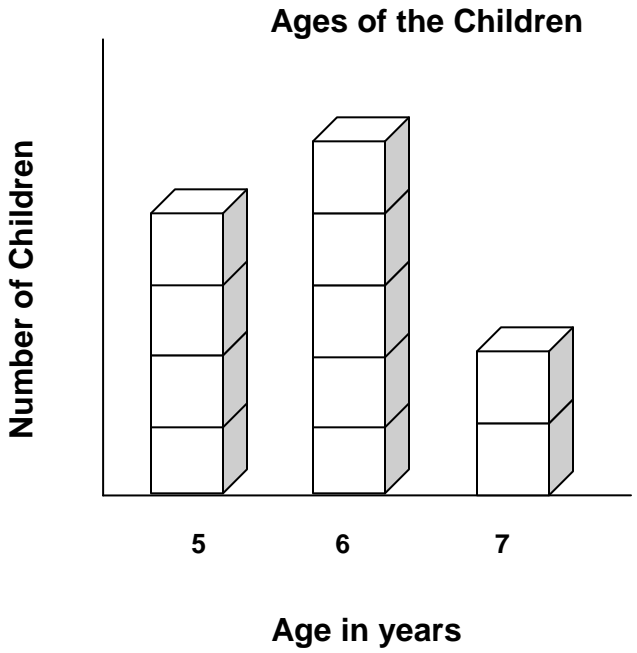

This graph shows the ages of a group of children.

How many children are five years old? _____

How many more children are 6 years old than 5 years old? _____

How many more children are 6 years old than 7 years old? _____

How many children are there altogether? _____

NAME _____ **LESSON** **94**

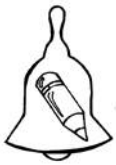

$$\begin{array}{r} 13 \\ +24 \\ \hline \end{array}$$

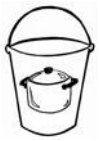

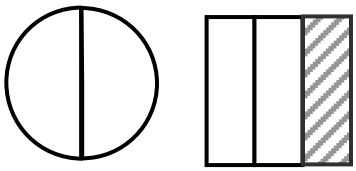

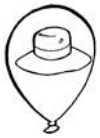

_____

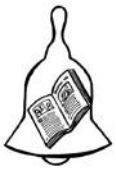

$$\begin{array}{r} 23 \\ +12 \\ \hline \end{array}$$

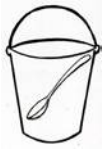

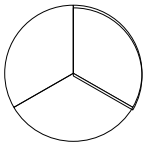

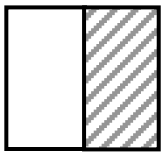

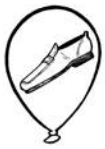

_____

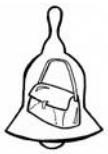

$$\begin{array}{r} 25 \\ +21 \\ \hline \end{array}$$

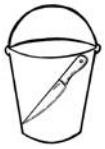

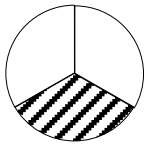

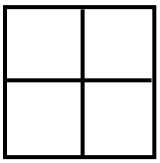

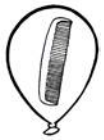

_____

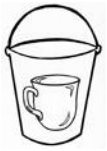

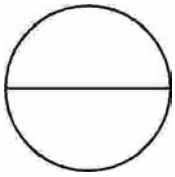

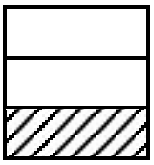

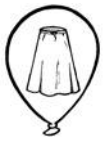

_____

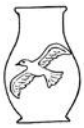

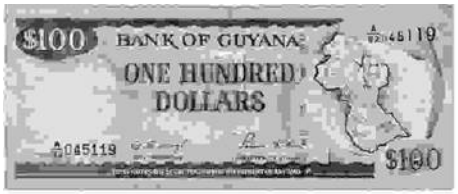

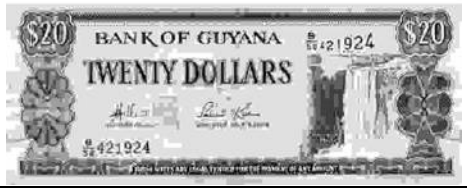

$100
BANK OF GUYANA
ONE HUNDRED DOLLARS
$100

$20
BANK OF GUYANA
TWENTY DOLLARS
$20

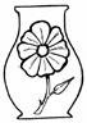

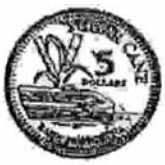
5

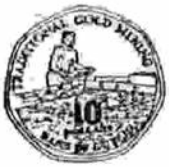
10

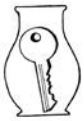

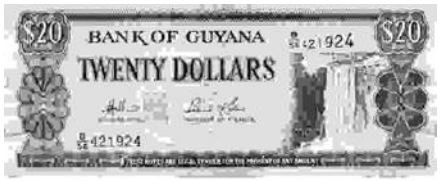

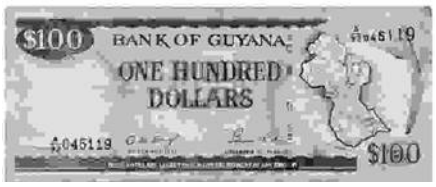

$20
BANK OF GUYANA
TWENTY DOLLARS
$20

$100
BANK OF GUYANA
ONE HUNDRED DOLLARS
$100

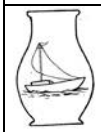

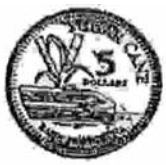
5

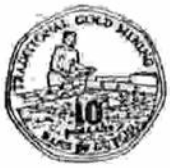
10

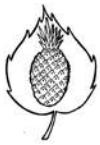

8 - 6 = _____

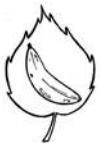

9 - 3 = _____

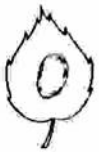

7 - 4 = _____

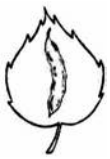

5 - 2 = _____

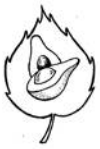

8 - 5 = _____

NAME _____ **LESSON** **95**

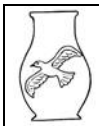

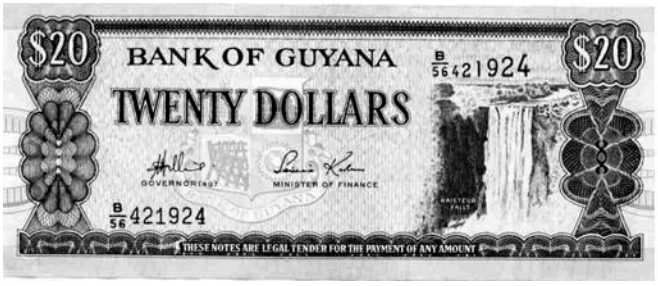

_____	$\frac{1}{2}$ $\frac{1}{3}$	_____
_____	$\frac{1}{2}$ $\frac{1}{3}$	_____
_____	$\frac{1}{2}$ $\frac{1}{3}$	_____
_____	$\frac{1}{2}$ $\frac{1}{3}$	_____
_____	$\frac{1}{2}$ $\frac{1}{3}$	_____

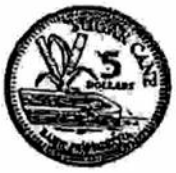

$20
BANK OF GUYANA
TWENTY DOLLARS
$20
B 56 421924
GOVERNOR(ag)
MINISTER OF FINANCE
B 56 421924
THESE NOTES ARE LEGAL TENDER FOR THE PAYMENT OF ANY AMOUNT

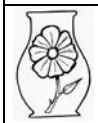

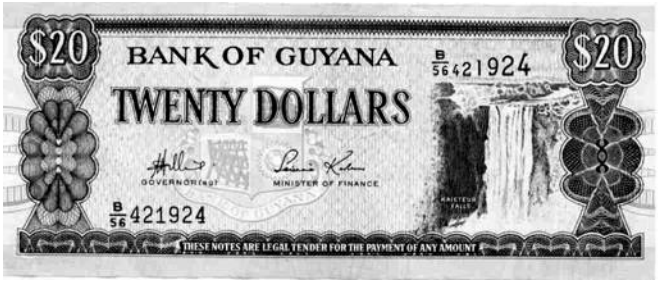

5
DOLLARS

$ _____

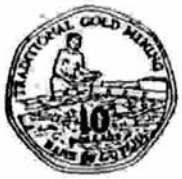

$20
BANK OF GUYANA
TWENTY DOLLARS
$20
B 56 421924
GOVERNOR(ag)
MINISTER OF FINANCE
B 56 421924
THESE NOTES ARE LEGAL TENDER FOR THE PAYMENT OF ANY AMOUNT

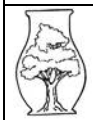

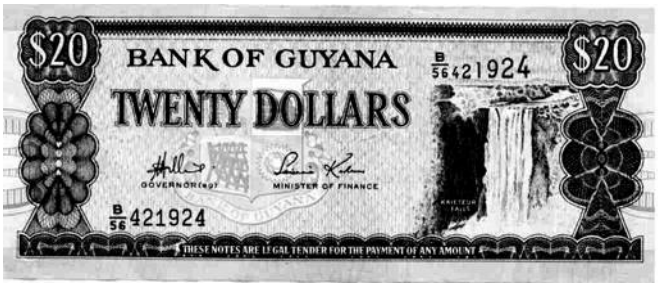

TRADITIONAL GOLD MINING
10

$ _____

$20
BANK OF GUYANA
TWENTY DOLLARS
$20
B 56 421924
GOVERNOR(ag)
MINISTER OF FINANCE
B 56 421924
THESE NOTES ARE LEGAL TENDER FOR THE PAYMENT OF ANY AMOUNT

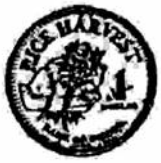
RICE HARVEST
1

$ _____

NAME _____ LESSON **95**

2	4		8	10	12		16		20

2	4				12				20

11

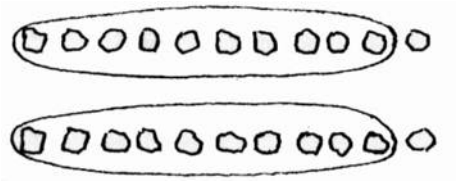

+ 11

12
+ 12

13
+ 13

NAME _____ LESSON **96**

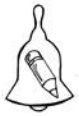 ____	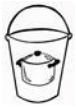 50 60 70	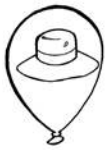 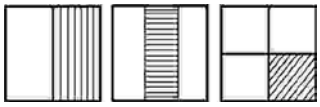 $\frac{1}{2}$ $\frac{1}{3}$ $\frac{1}{4}$	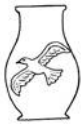 1 4 +2 0
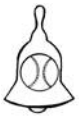 ____	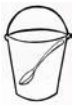 38 53 87	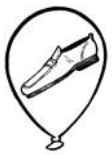 $\frac{1}{2}$ $\frac{1}{3}$ $\frac{1}{4}$	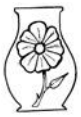 2 3 +4 0
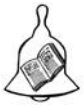 ____	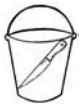 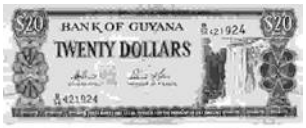 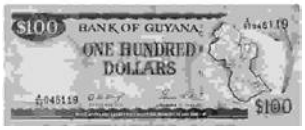 	 $\frac{1}{2}$ $\frac{1}{3}$ $\frac{1}{4}$	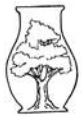 1 2 +1 0
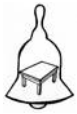 ____	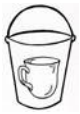 49 39 59	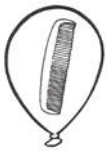 $\frac{1}{2}$ $\frac{1}{3}$ $\frac{1}{4}$	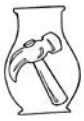 2 8 +4 0
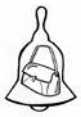 ____	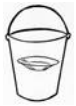 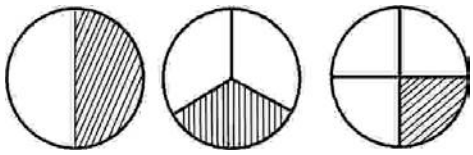 $\frac{1}{2}$ $\frac{1}{3}$ $\frac{1}{4}$		

_____ 18

_____ 15

_____ 13

_____ 12

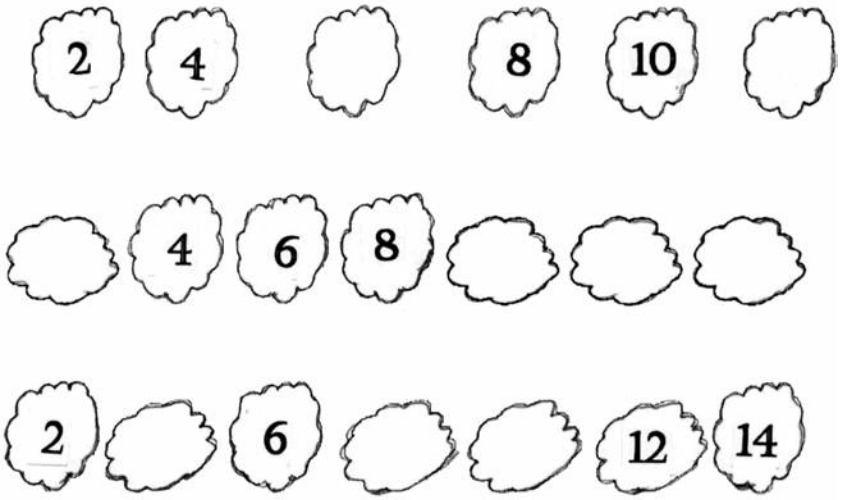

_____ 9

_____ 6

_____ 20

_____ 14

_____ 10

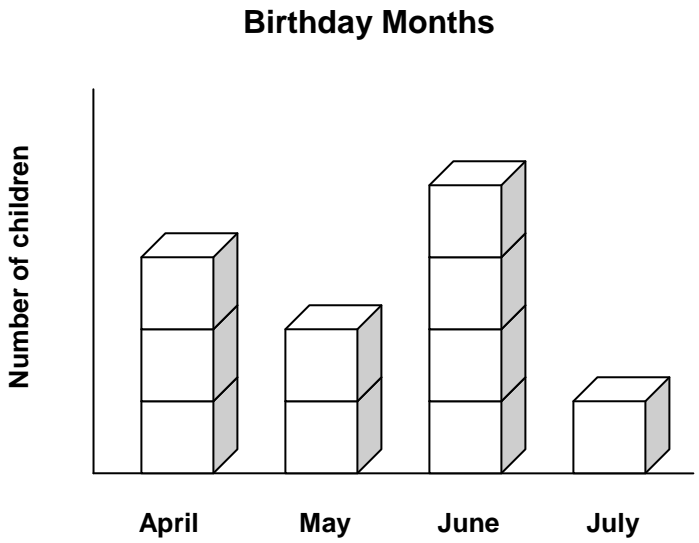

NAME _____ LESSON **97**

2		6	8		12			18	20

10	12		16		20	22			28

10			16	18		22		26	

53 77 45 73 26 86

28 13 10 58 67

71 36 22 30 82

32 65 41 18 21 37

14 67 23 85 62 50

27 63 57 12

NAME _____ LESSON **98**

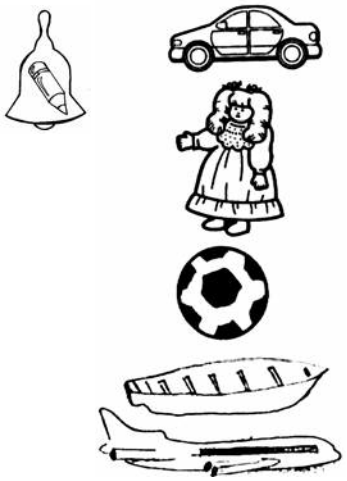

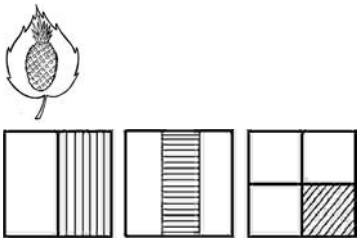

$\frac{1}{2}$ $\frac{1}{3}$ $\frac{1}{4}$

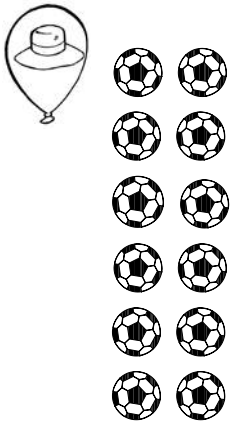

_____

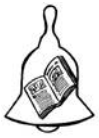

$\frac{1}{2}$ $\frac{1}{3}$ $\frac{1}{4}$

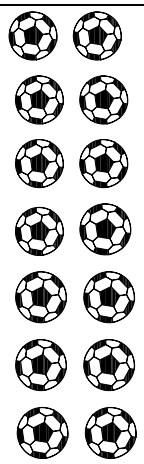

_____

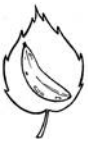

$\frac{1}{2}$ $\frac{1}{3}$ $\frac{1}{4}$

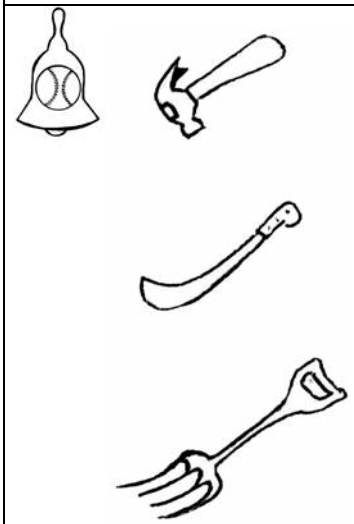

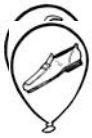

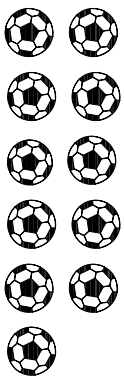

_____

$\frac{1}{2}$ $\frac{1}{3}$ $\frac{1}{4}$

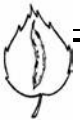

19_____ 29_____ 39_____

2 ____ ____ ____ ____ ____ ____ ____ ____ ____

20 ____ ____ ____ ____ ____ ____ ____ ____ ____

2 + 5 = _____

8 - 4 = _____

7 + 2 = _____

6 - 3 = _____

5 + 4 = _____

9 - 5 = _____

NAME _____ **LESSON** **99**

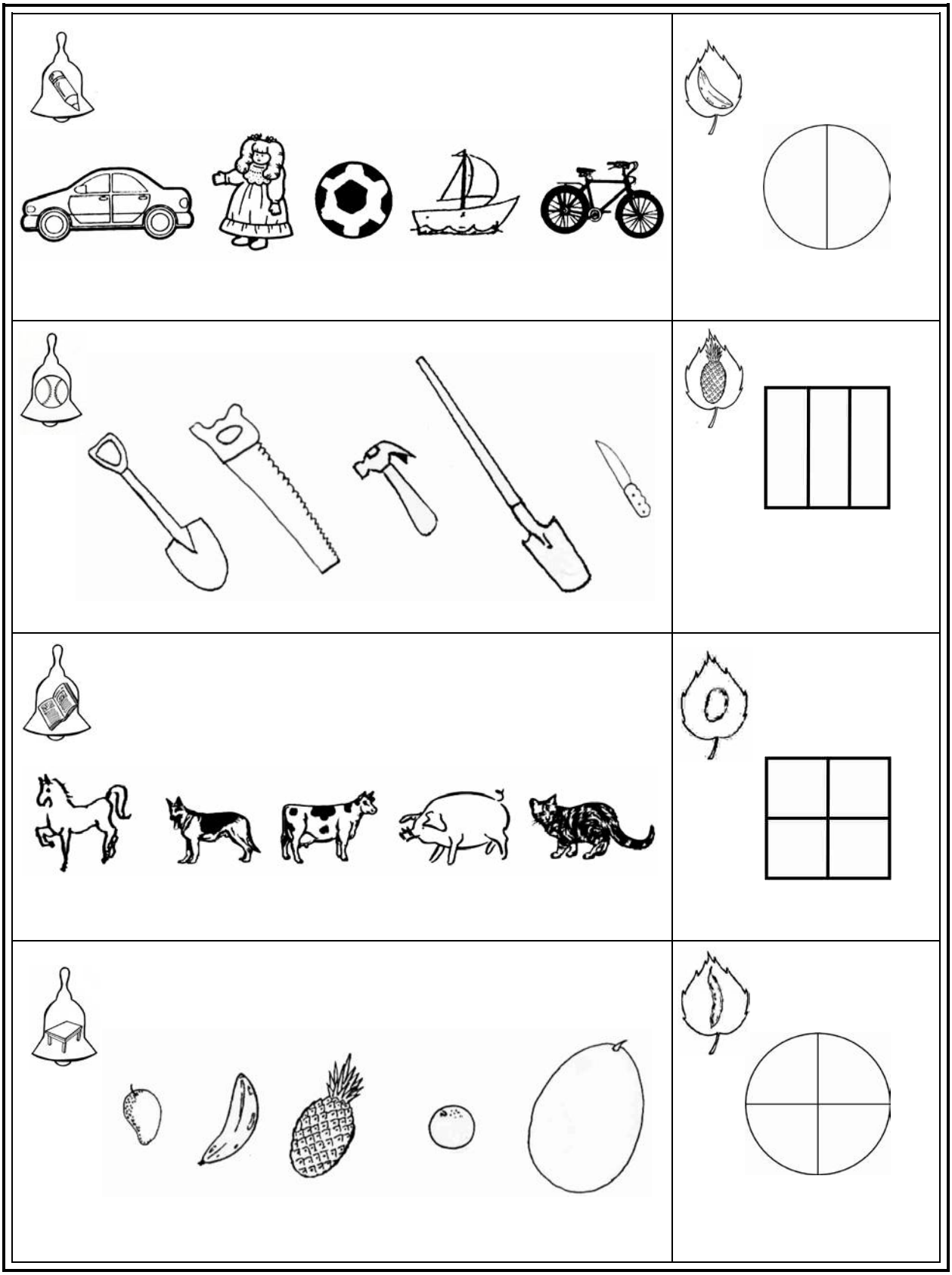

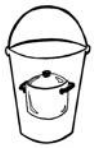 2 5 +1 3	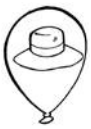 1 2	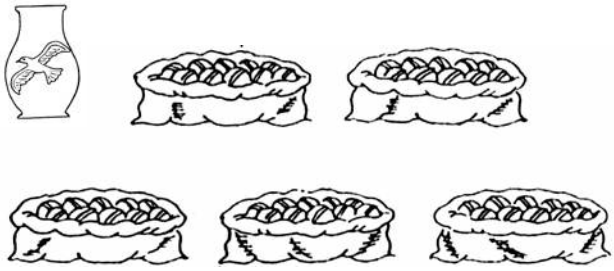 _____
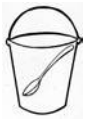 3 2 +1 6	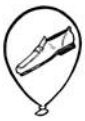 1 3	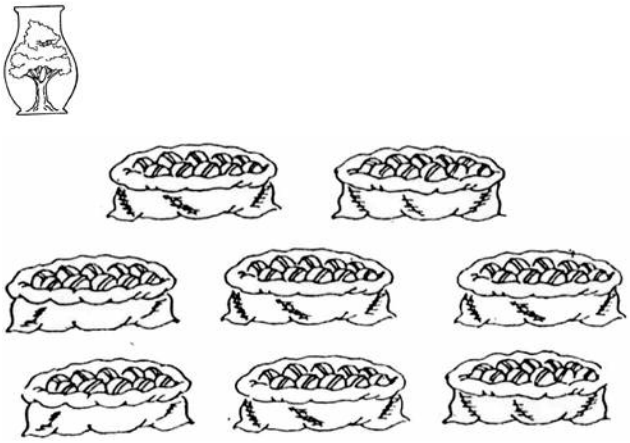 _____
	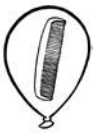 1 4	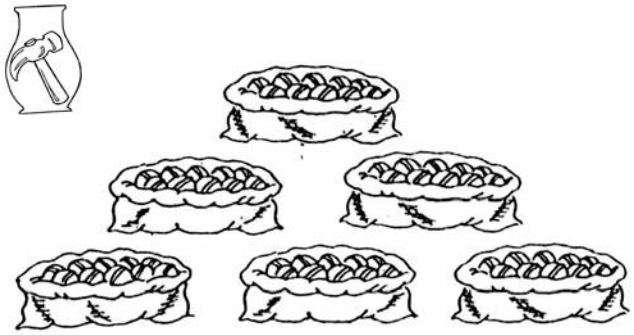 _____

NAME _____ **LESSON** **100**

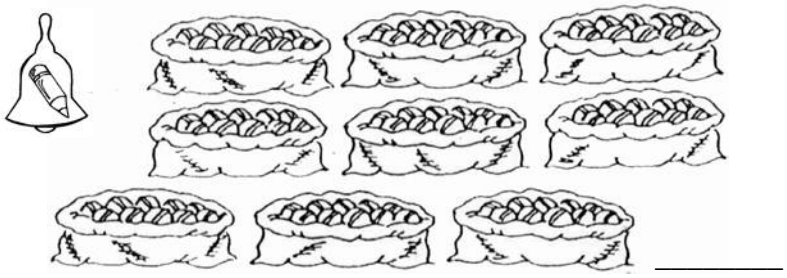

_____

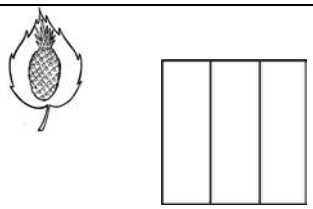

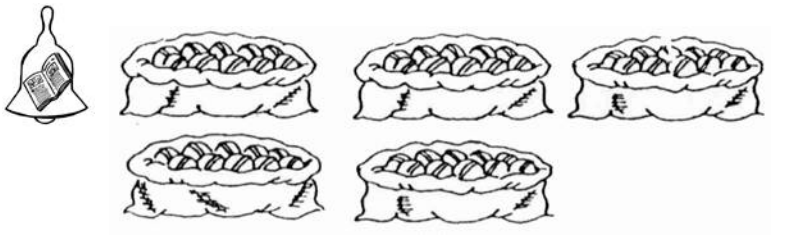

_____

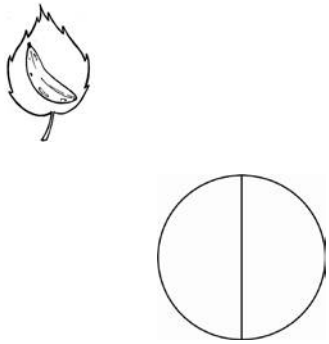

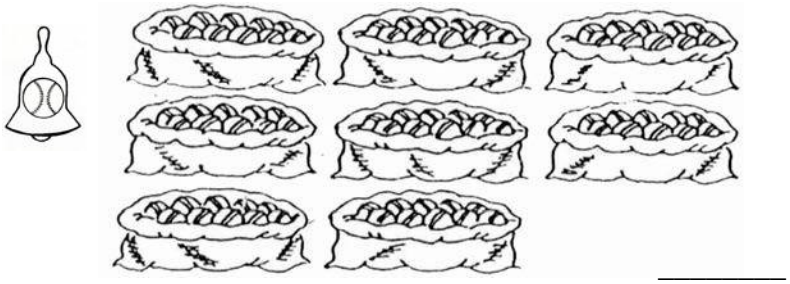

_____

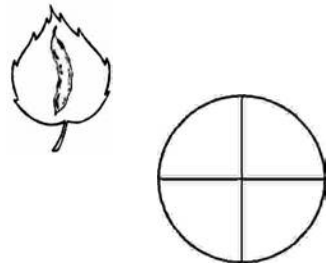

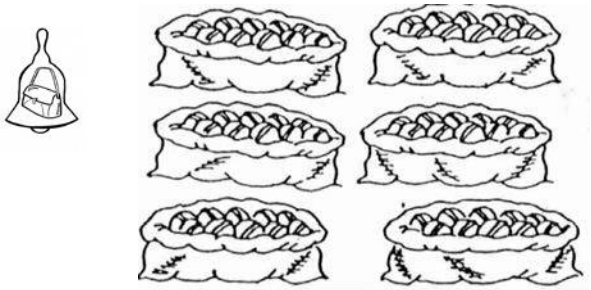

_____

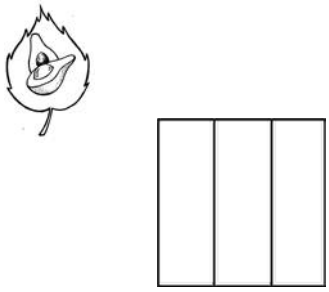

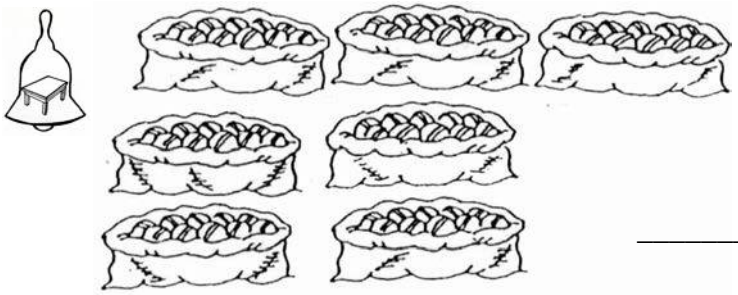

_____

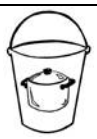

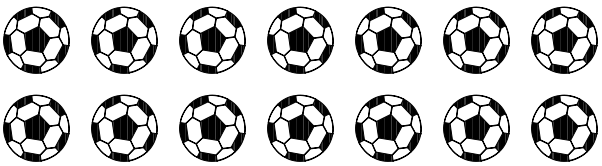

_____

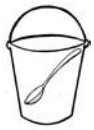

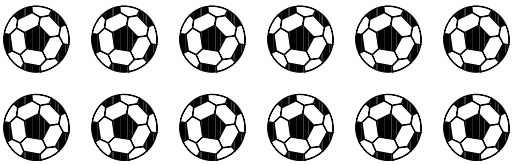

_____

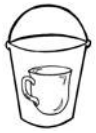

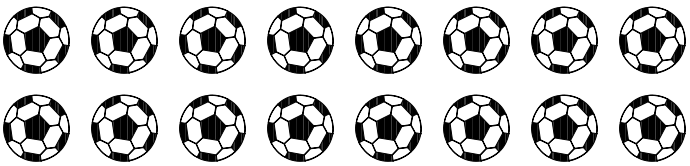

_____

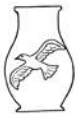

6 - 4 = _____

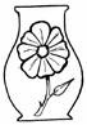

6 + 4 =_____

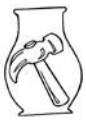

5 - 3 = _____

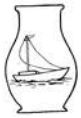

5 + 3 = _____

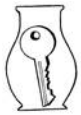

7 - 4 = _____

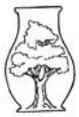

7 + 4 = _____

NAME _____ REVIEW – WEEK 25

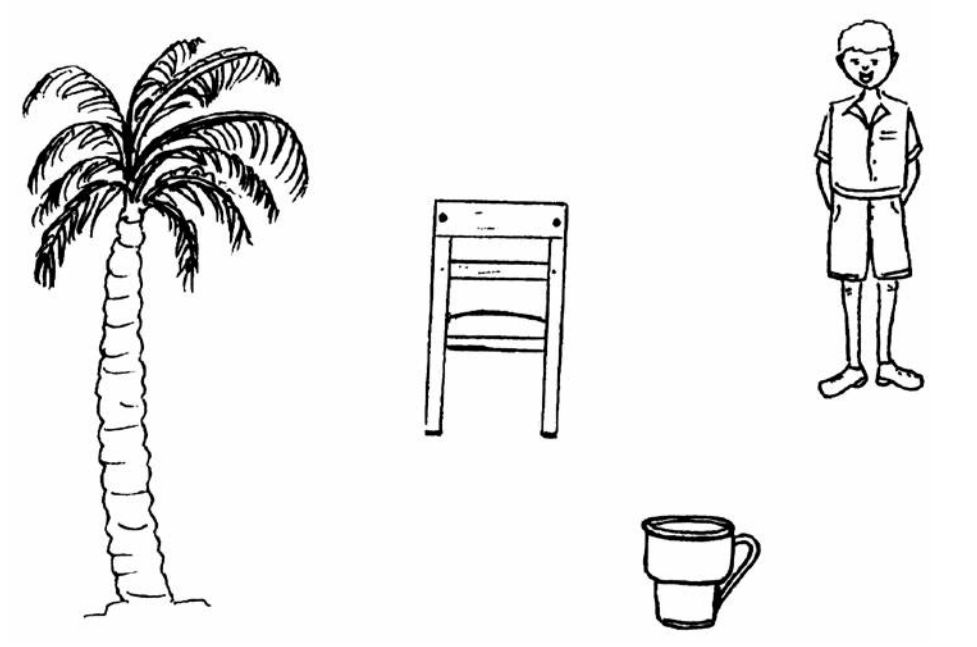

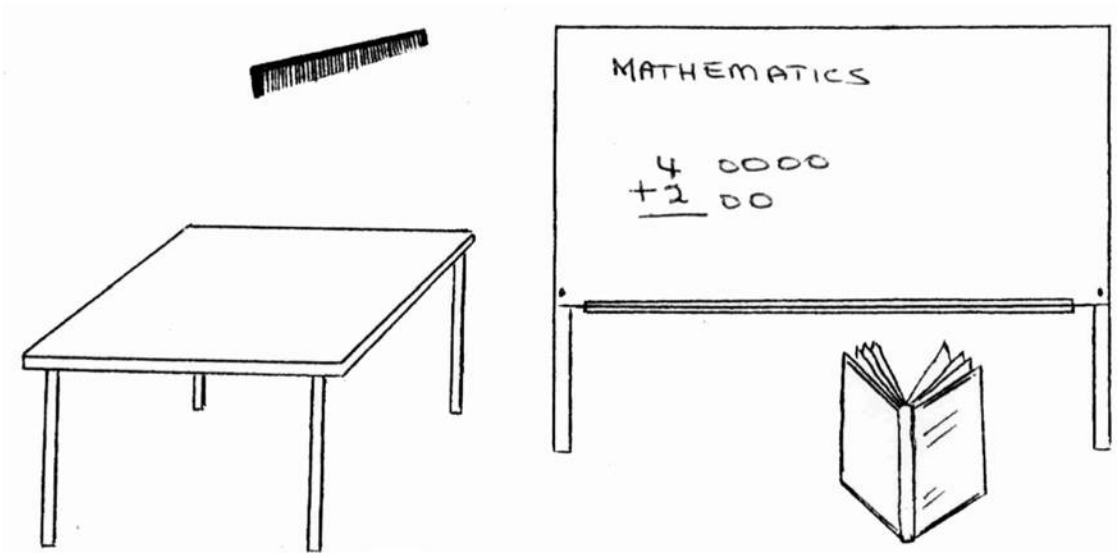

2		6					16		20

	4	6			12				20

10	12				20		24		

10			16			22			28

12		16		20				28	

12			18	20			26		30

www.education.gov.gy

www.education.gov.gy